Rekenspeurtocht

Bedankt voor het downloaden van de rekenspeurtochten. In deze pdf zitten drie verschillende speurtochten.

Hang de kaartjes buiten op het schoolplein en laat de kinderen het juiste getal schrijven op het werkblad. Er zijn twee verschillende werkbladen.

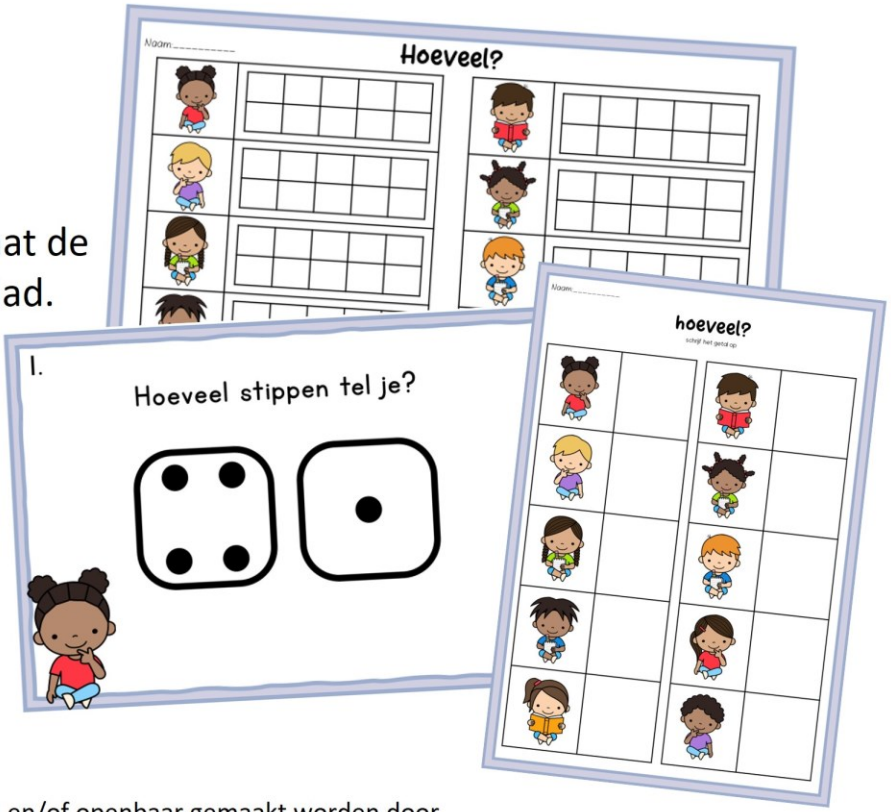

Tekst & vormgeving: Janina Folkersma © 2023
Alle rechten voorbehouden. Niets uit deze uitgave mag worden vermenigvuldigd en/of openbaar gemaakt worden door middel van druk, fotokopie, microfilm, publicatie op internet, of op welke wijze dan ook zonder voorafgaande toestemming van de auteur/uitgever. Dit zijn aangekochte afbeeldingen van bovenstaande illustrators.

© JufJanina

Rekenspeurtocht tot 6

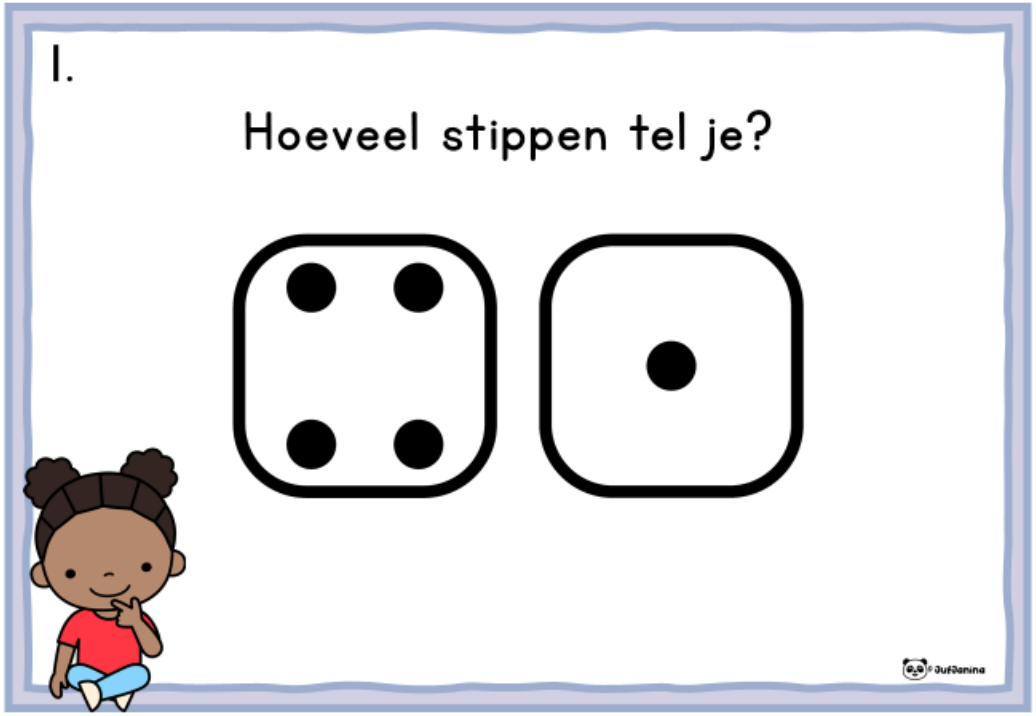

1.

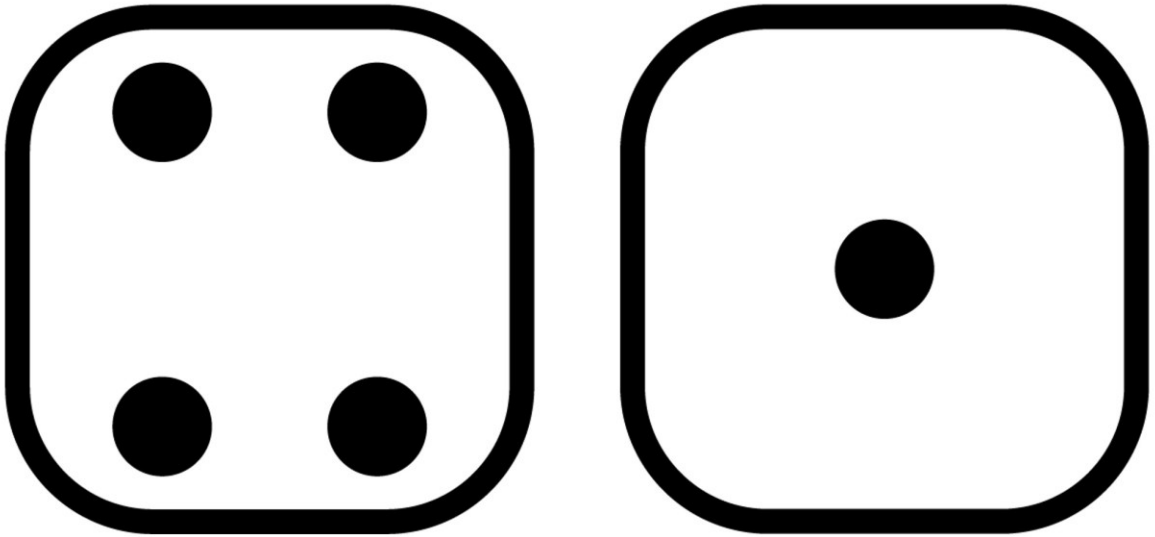

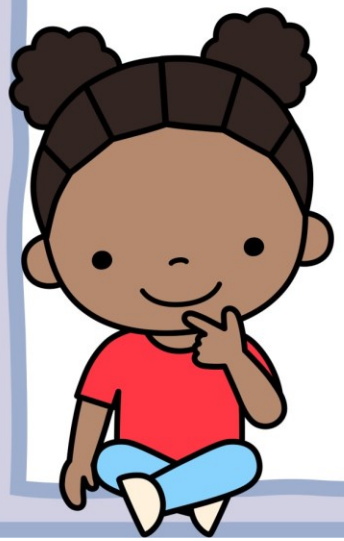

Hoeveel stippen tel je?

© JufJanina

2.

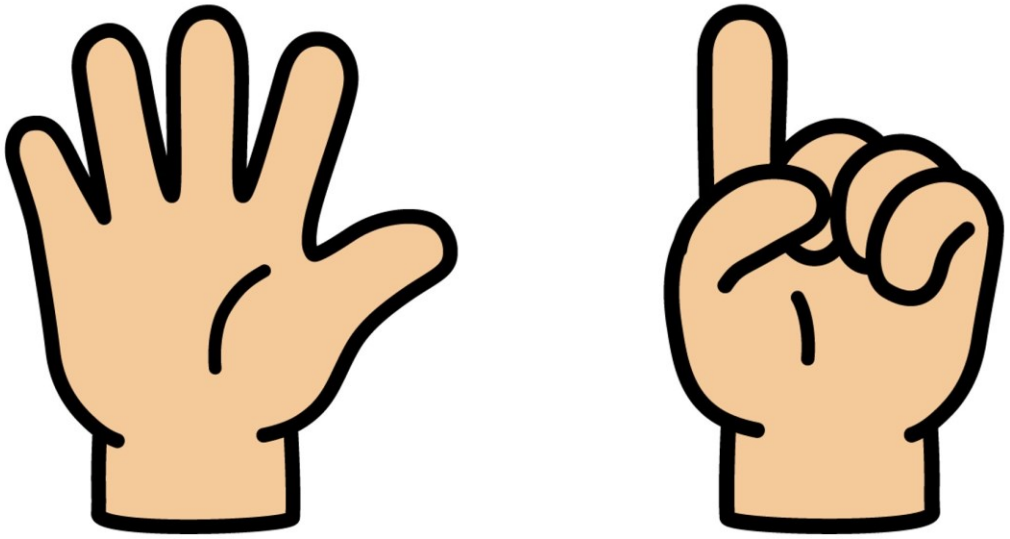

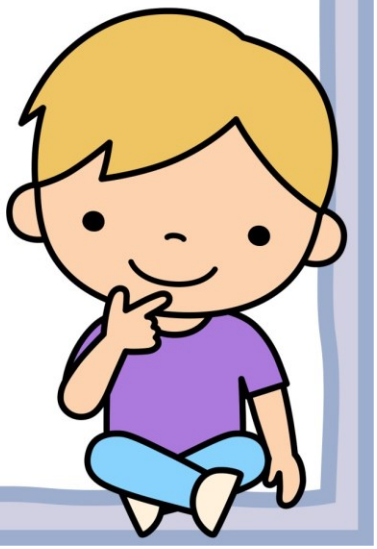

Welk getal is dit?

3.

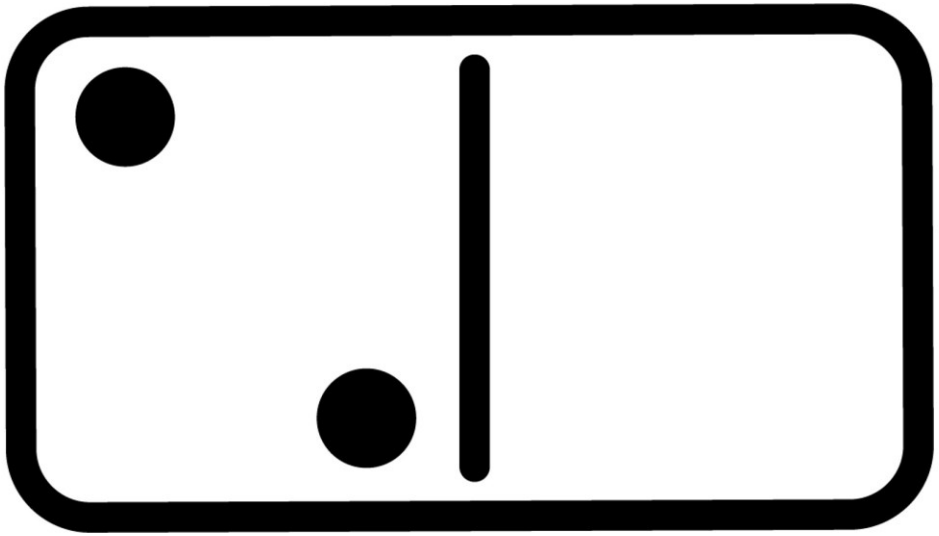

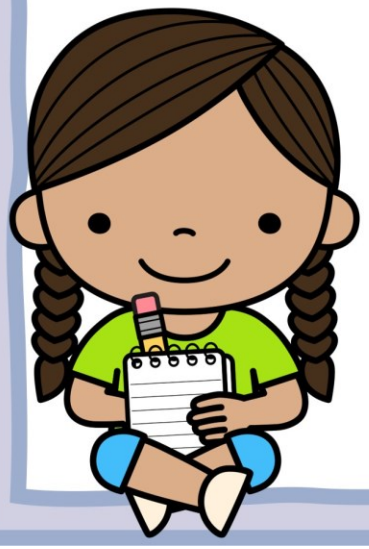

Hoeveel stippen tel je?

© JufJanina

4.

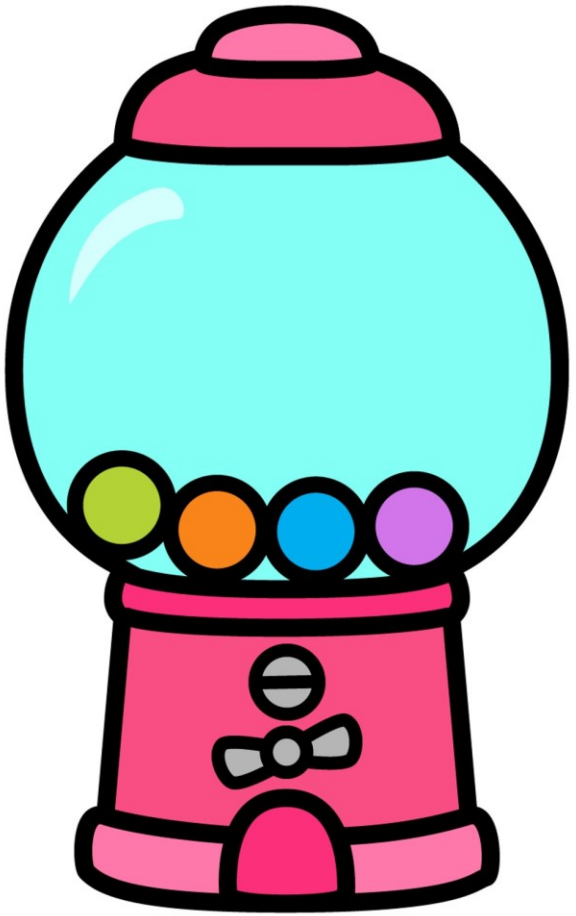

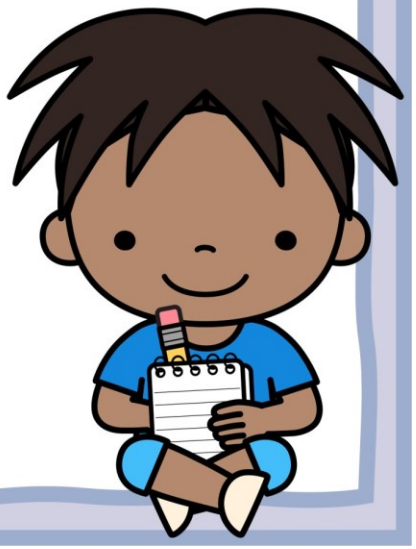

Hoeveel kauwgomballen tel je?

5.

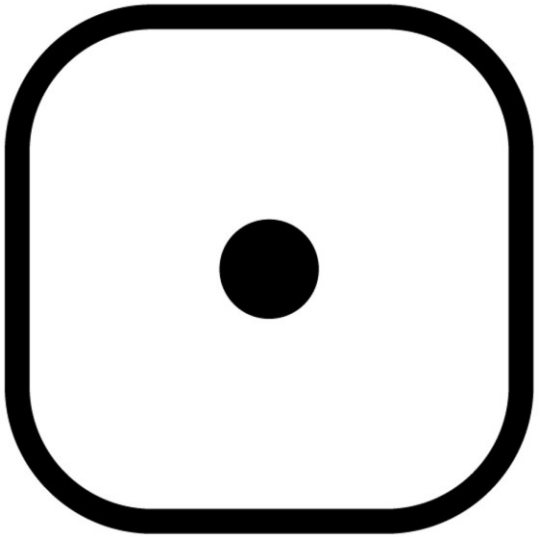

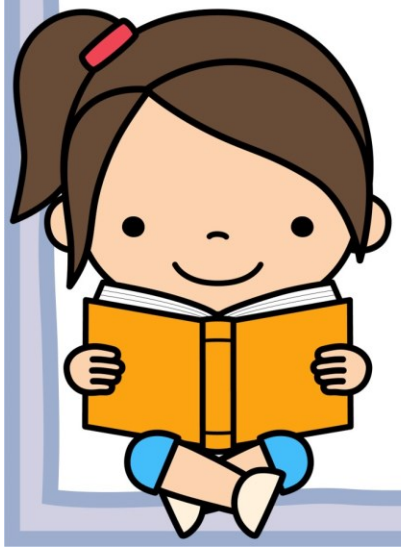

Hoeveel stippen tel je?

© JufJanina

6.

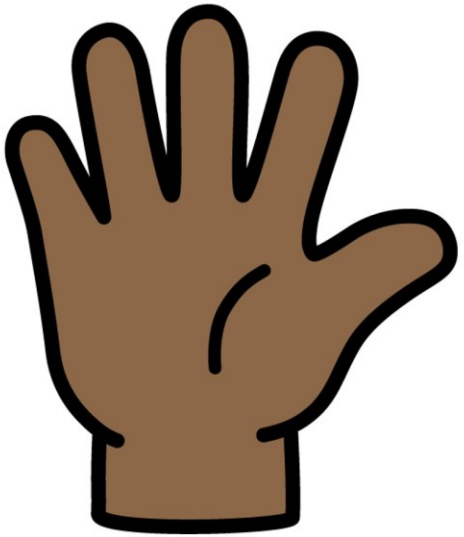

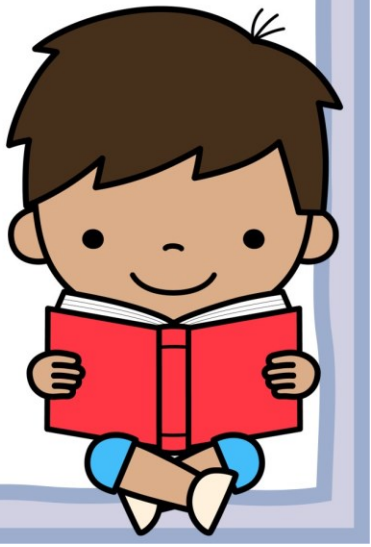

Welk getal is dit?

7.

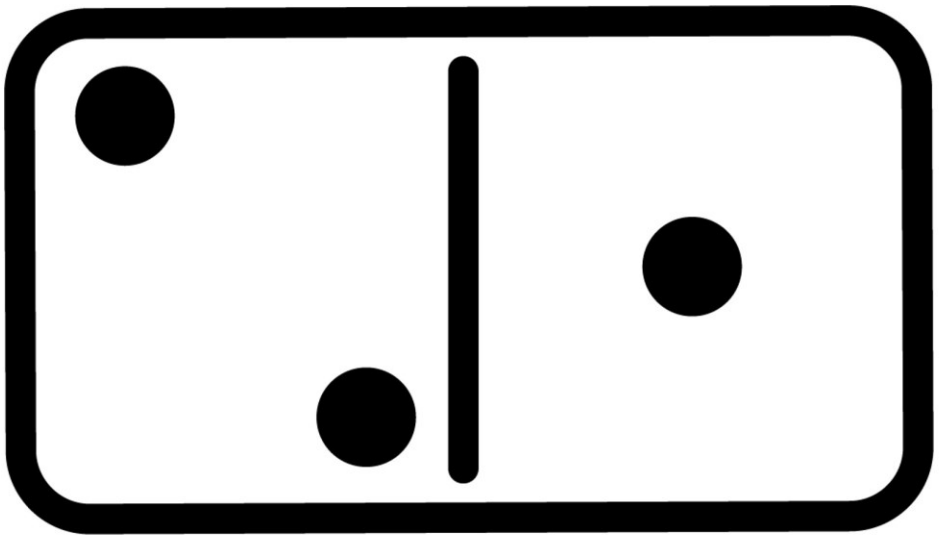

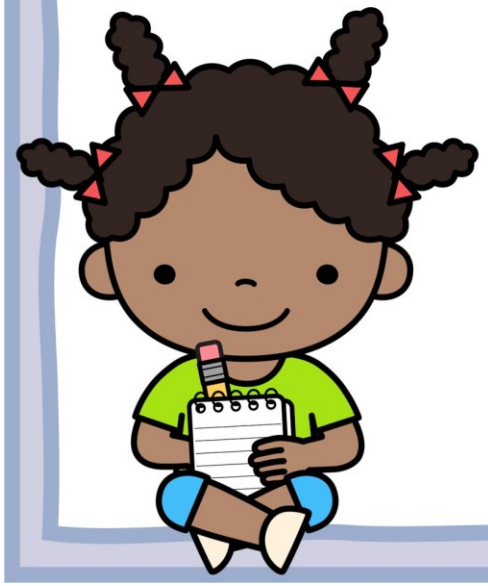

Hoeveel stippen tel je?

© JufJanina

8.

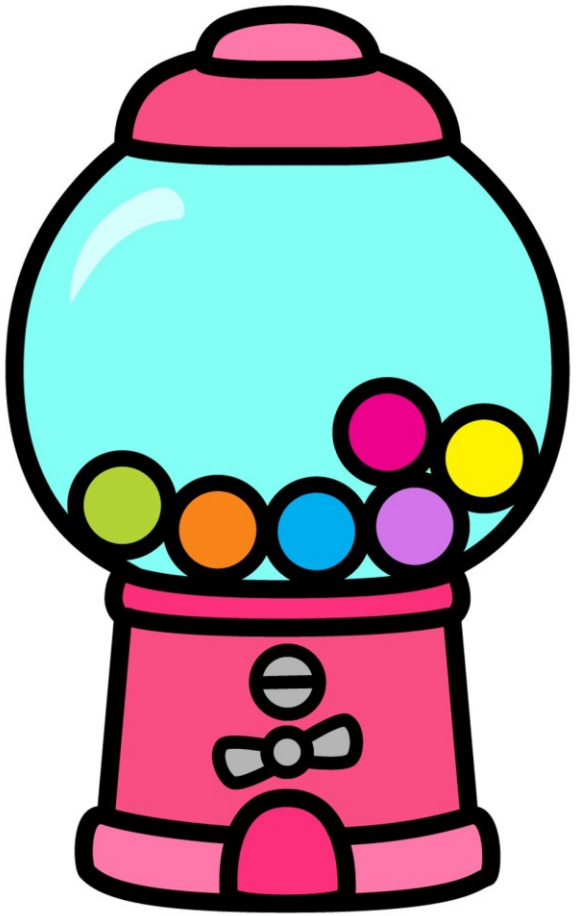

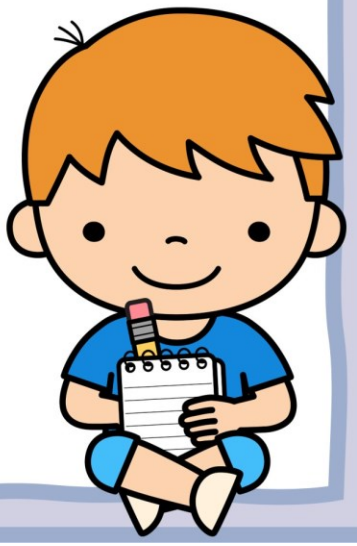

Hoeveel kauwgomballen tel je?

9.

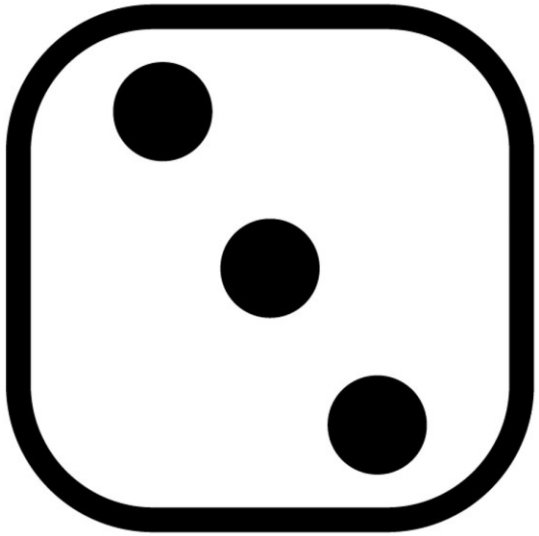

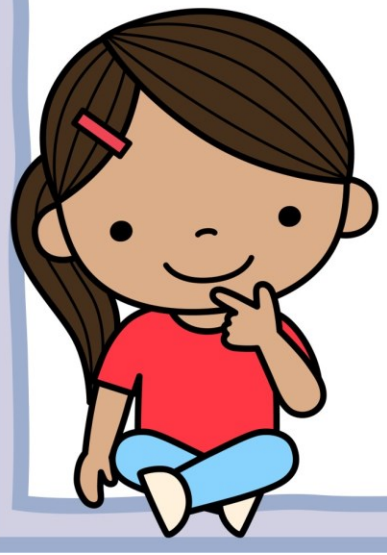

Hoeveel stippen tel je?

© JufJanina

10.

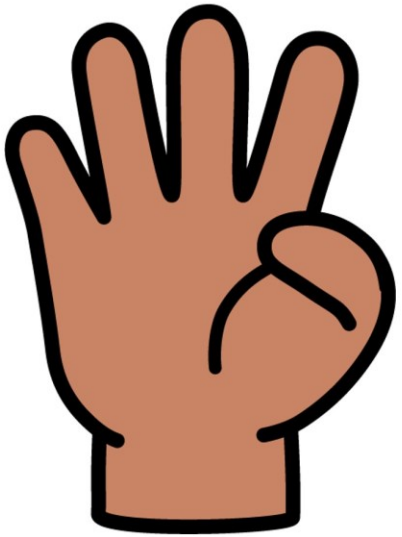

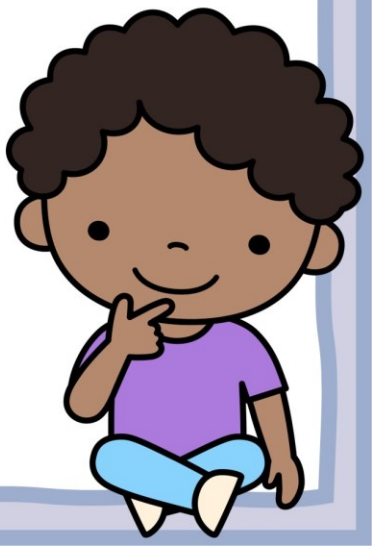

Welk getal is dit?

Naam:_____

Hoeveel?

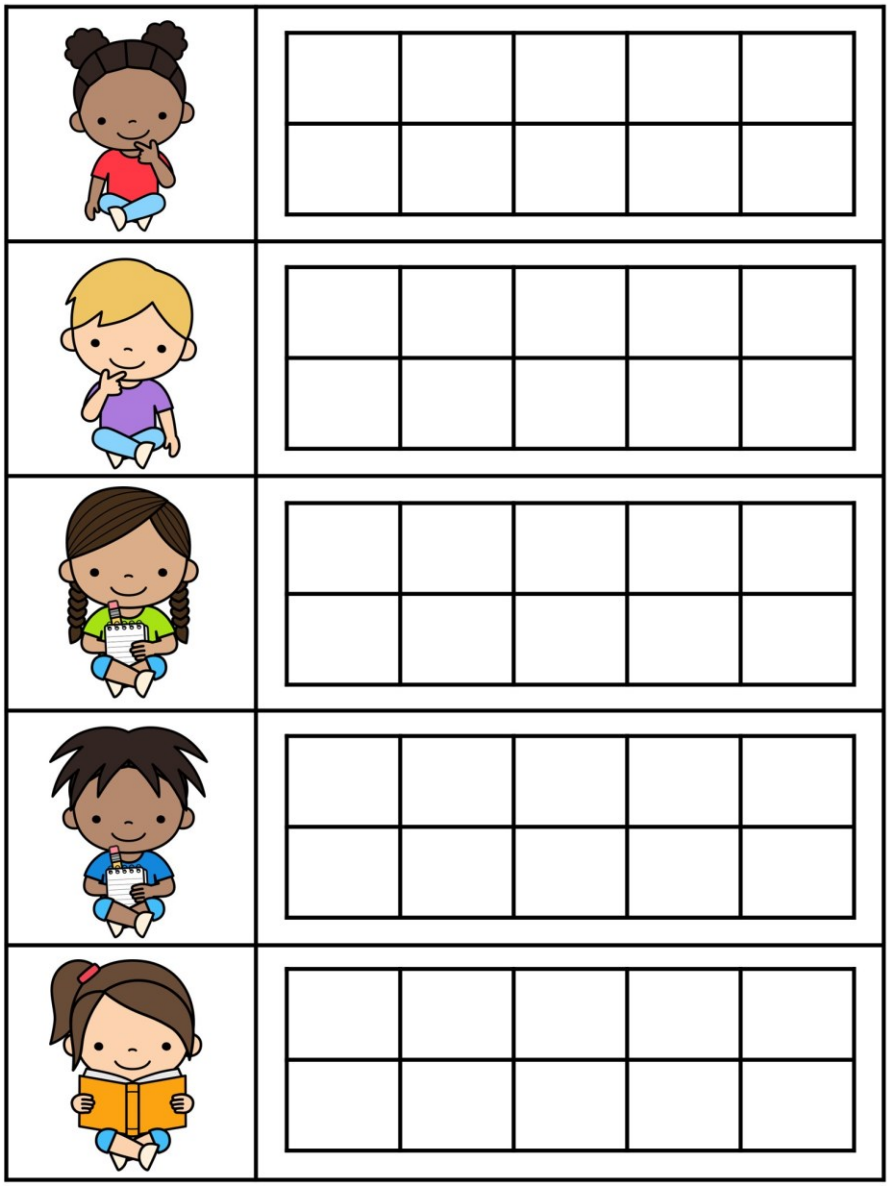

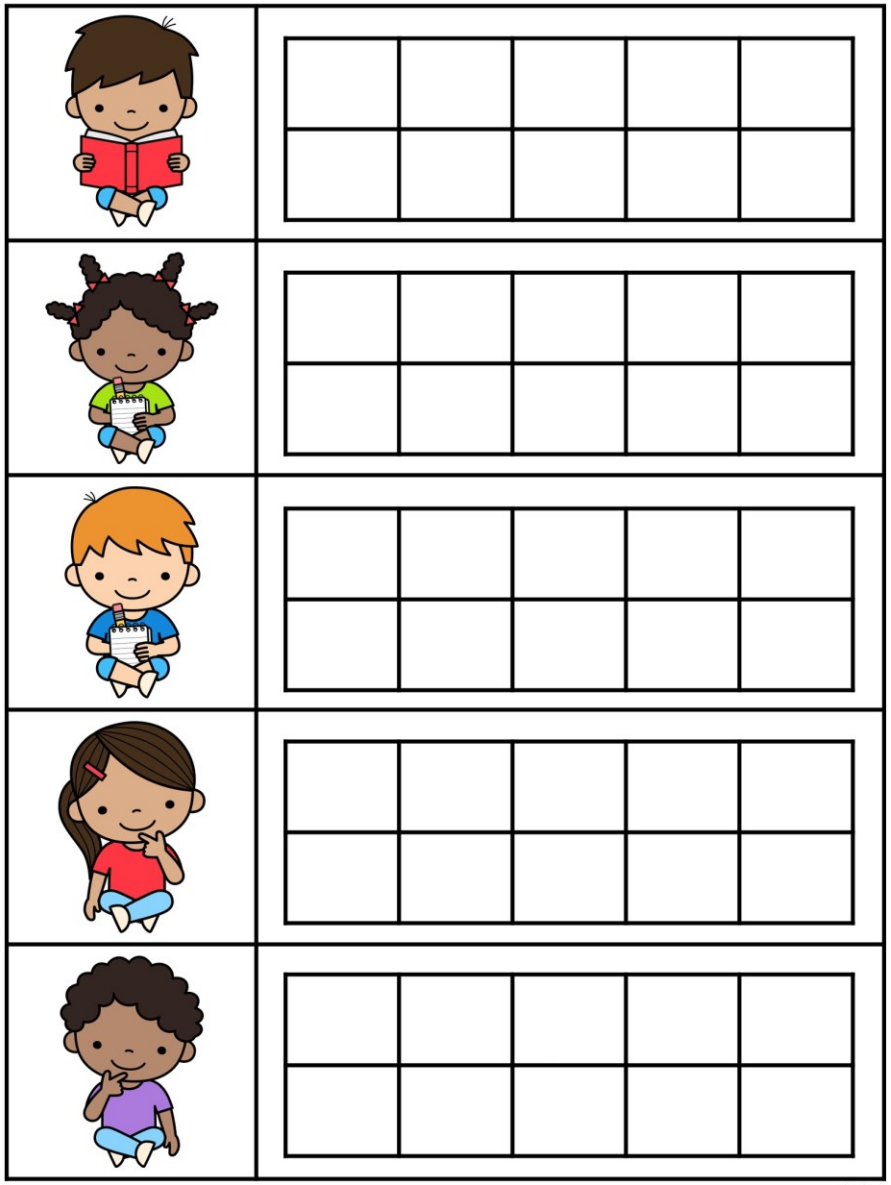

© JufJanina

antwoordenblad

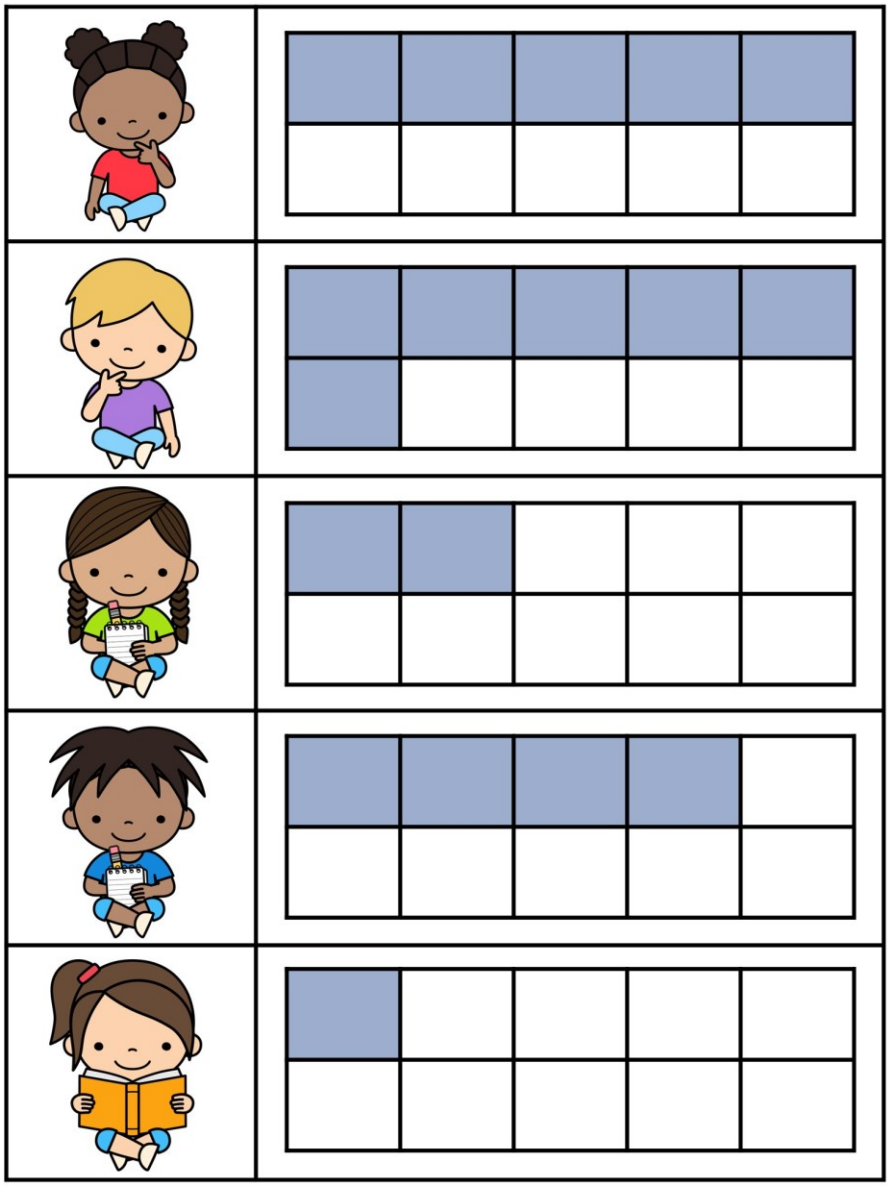

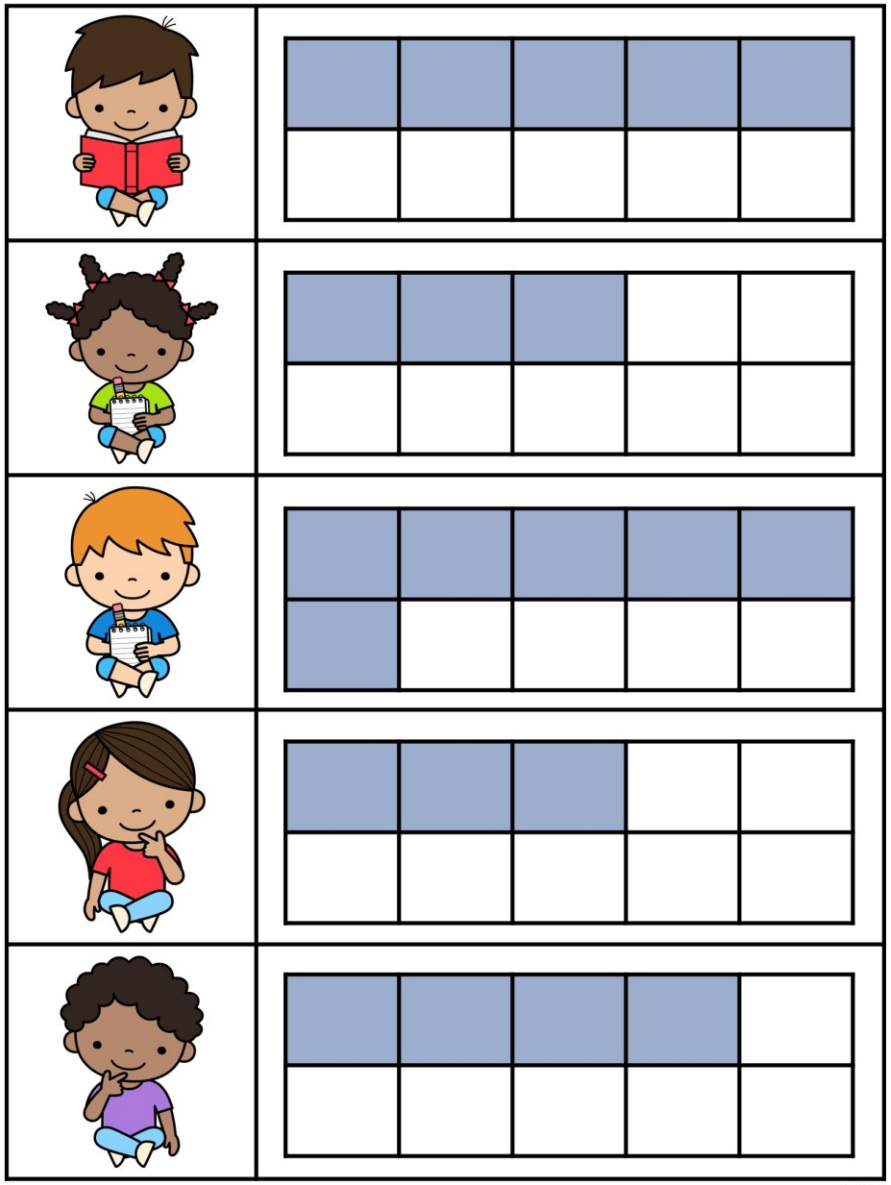

© JufJanina

Naam:_____

hoeveel?

schrijf het getal op

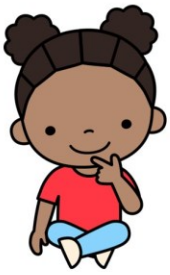		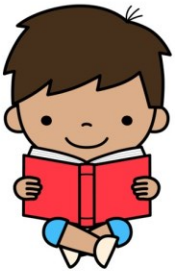	
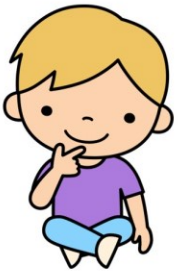		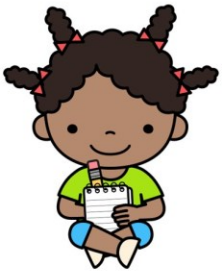	
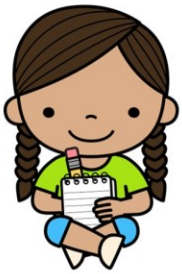		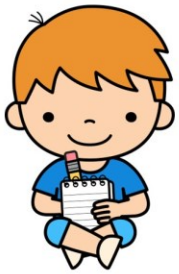	
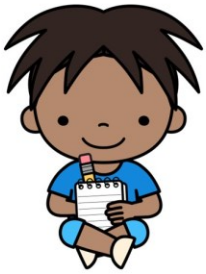		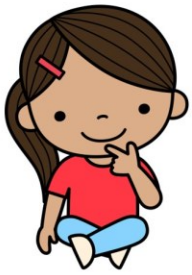	
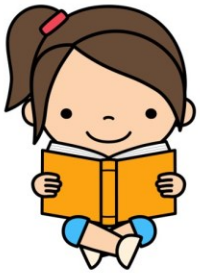		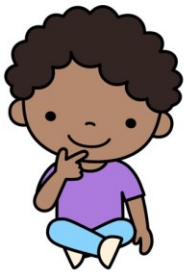	

© Jufdanina

antwoordenblad

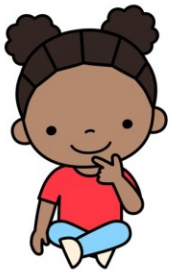	5	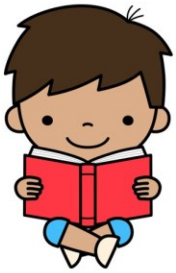	5
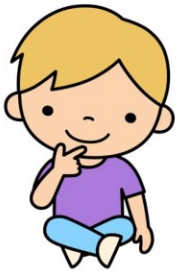	6	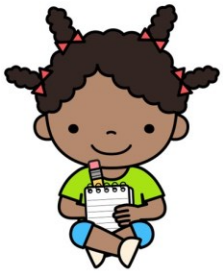	3
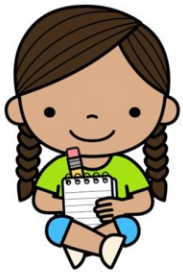	2	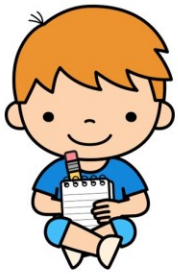	6
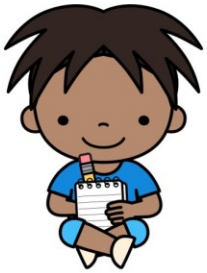	4	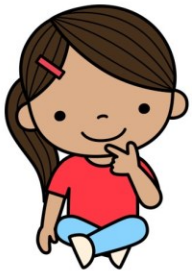	3
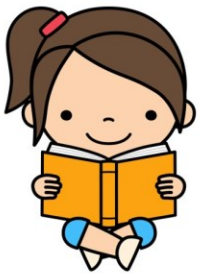	1	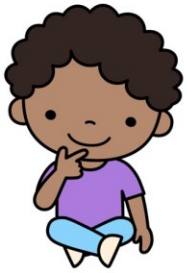	4

© Jufdanina

Rekenspeurtocht tot 12

4.

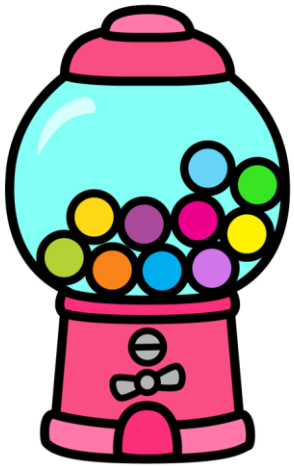

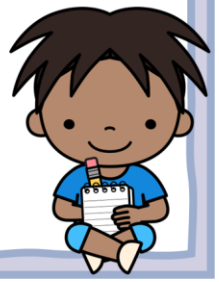

Hoeveel kauwgomballen tel je?

1.

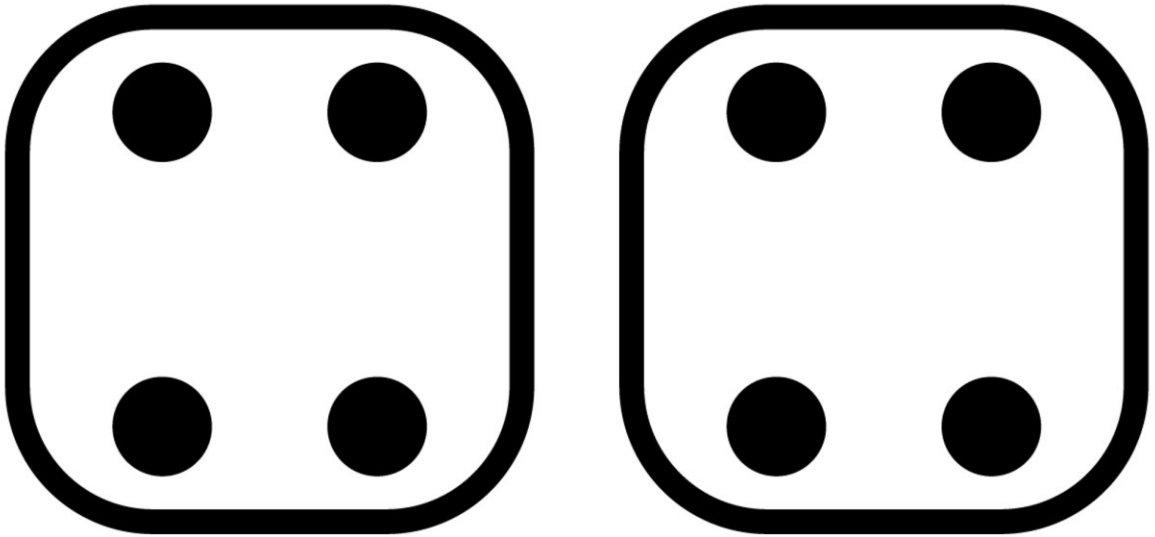

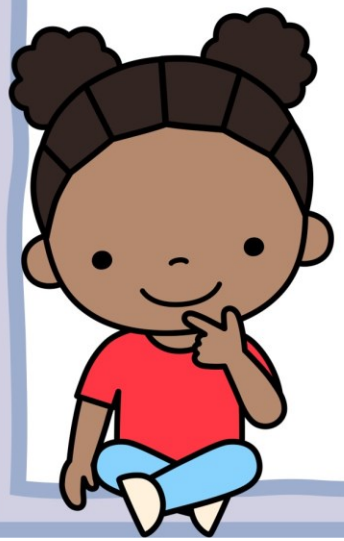

Hoeveel stippen tel je?

© JufJanina

2.

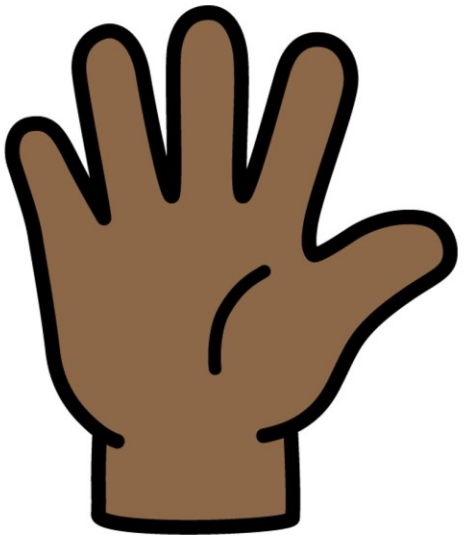

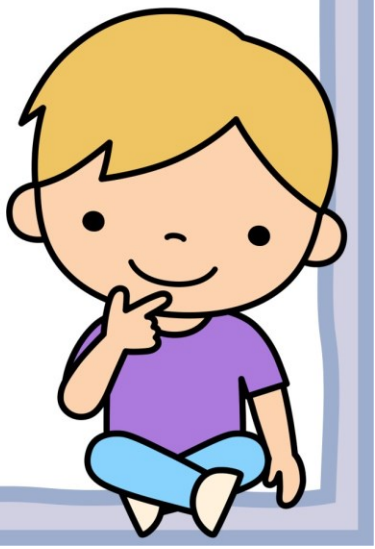

Welk getal is dit?

3.

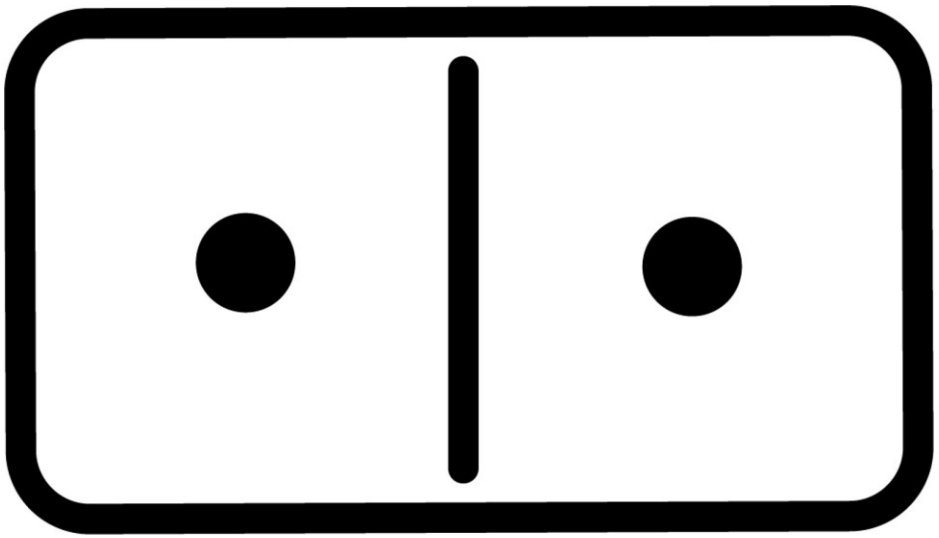

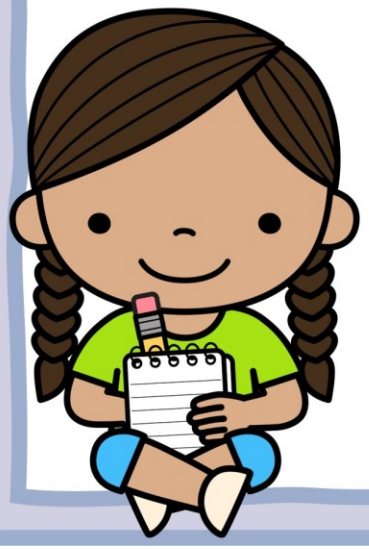

Hoeveel stippen tel je?

© JufJanina

4.

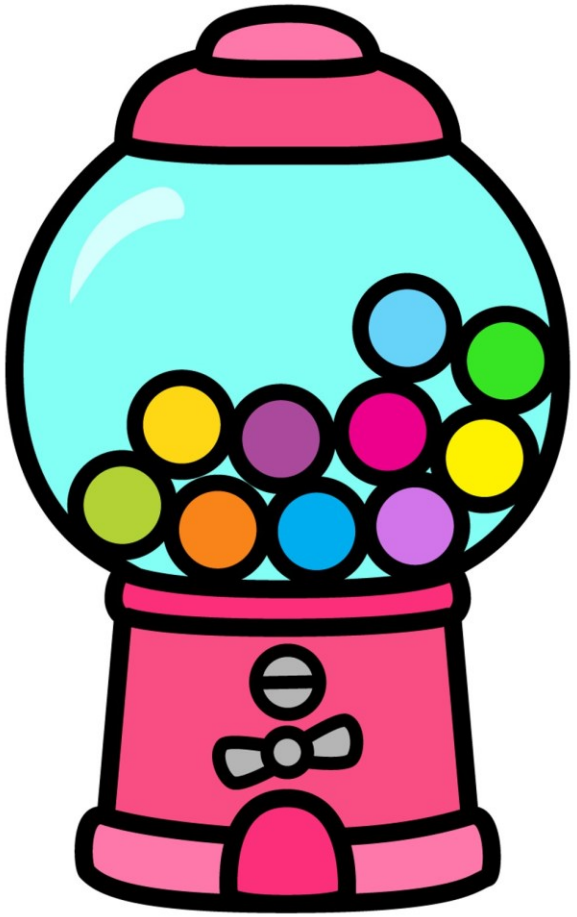

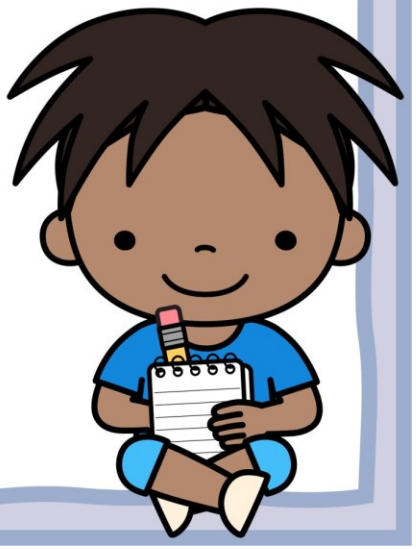

Hoeveel kauwgomballen tel je?

5.

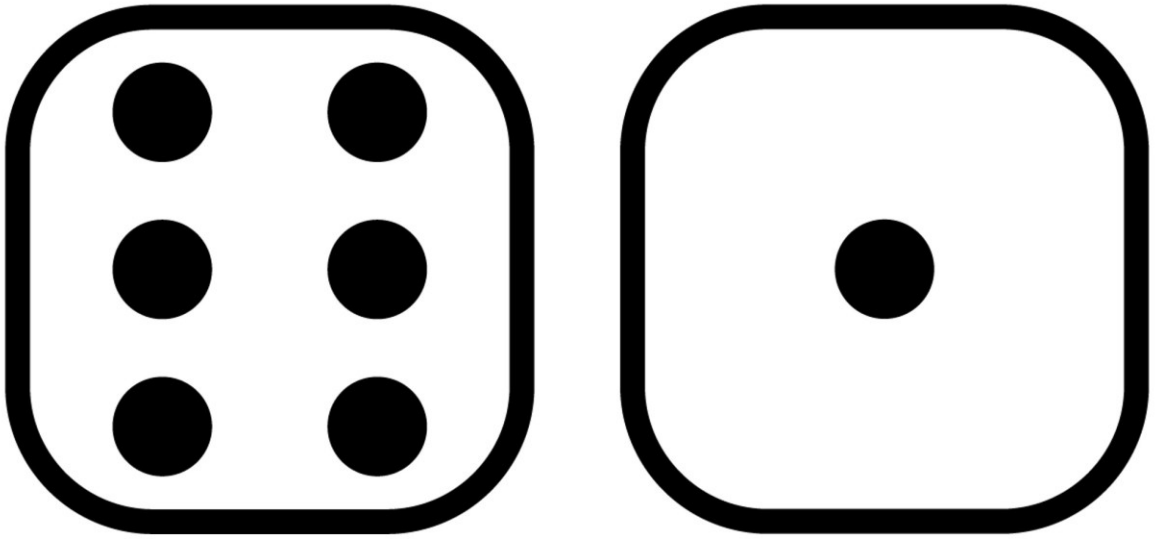

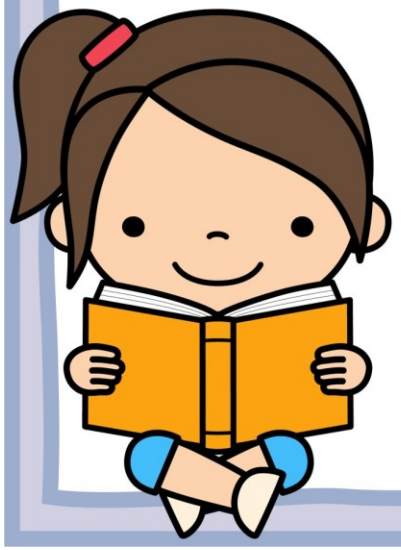

Hoeveel stippen tel je?

© JufJanina

6.

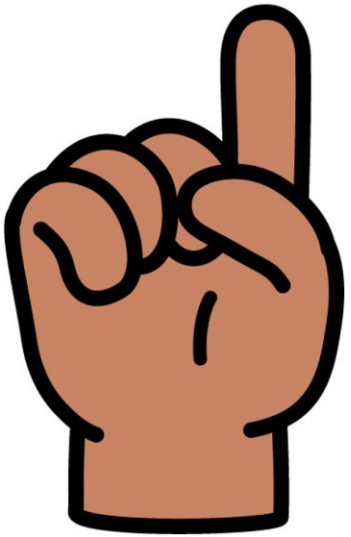

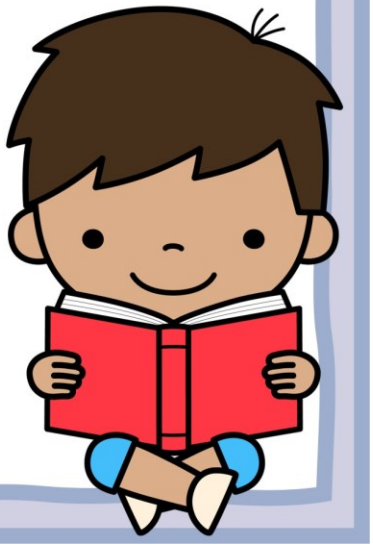

Welk getal is dit?

7.

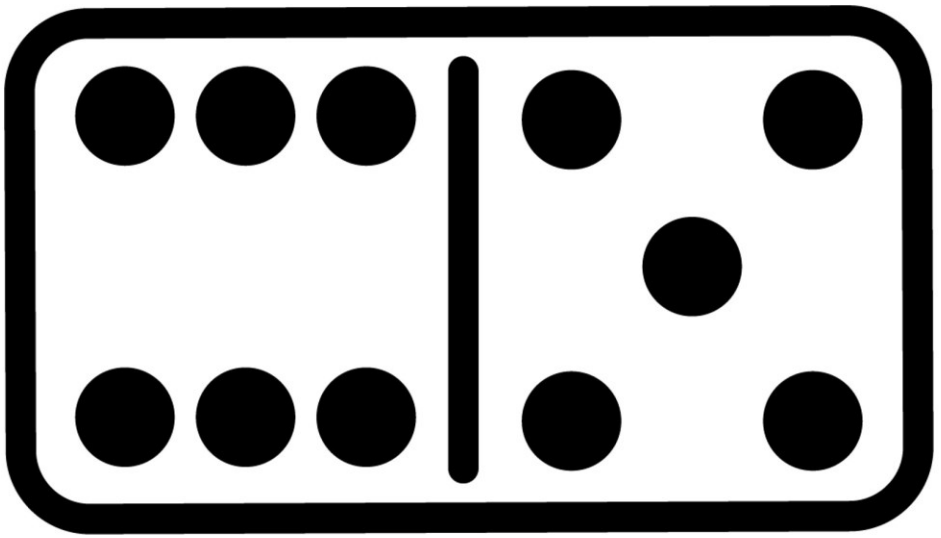

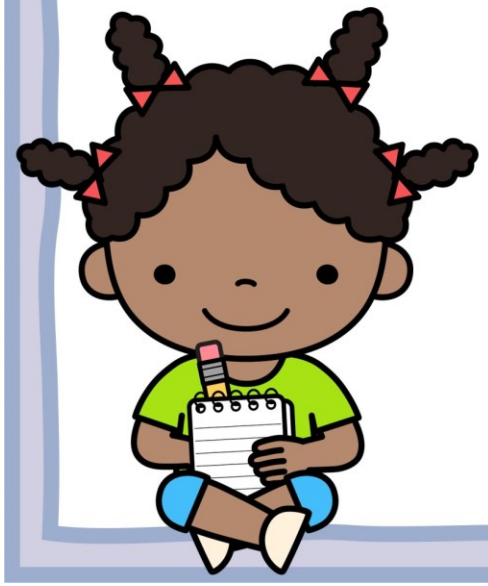

Hoeveel stippen tel je?

© JufJanina

8.

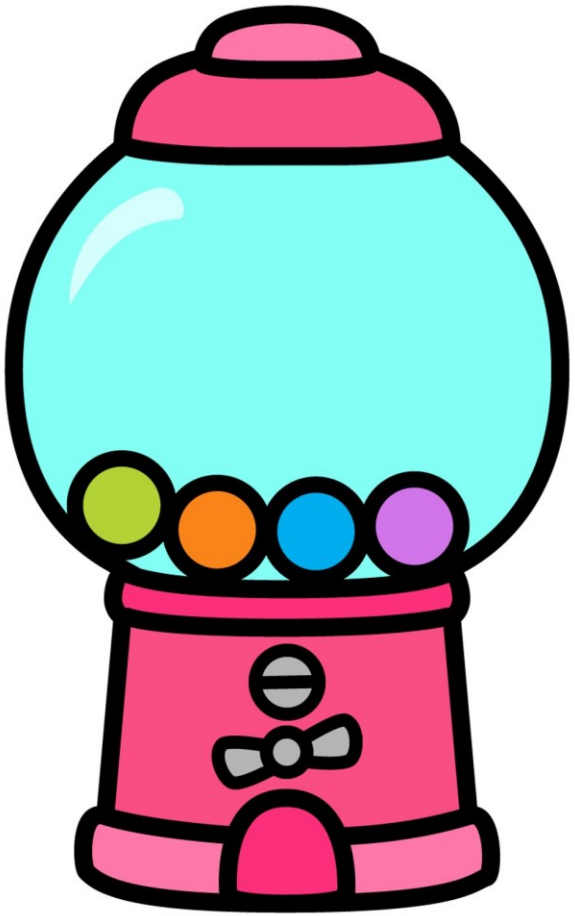

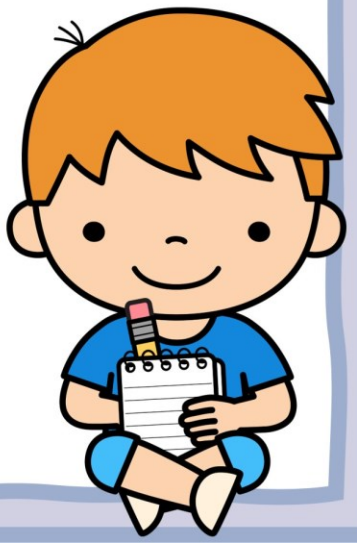

Hoeveel kauwgomballen tel je?

9.

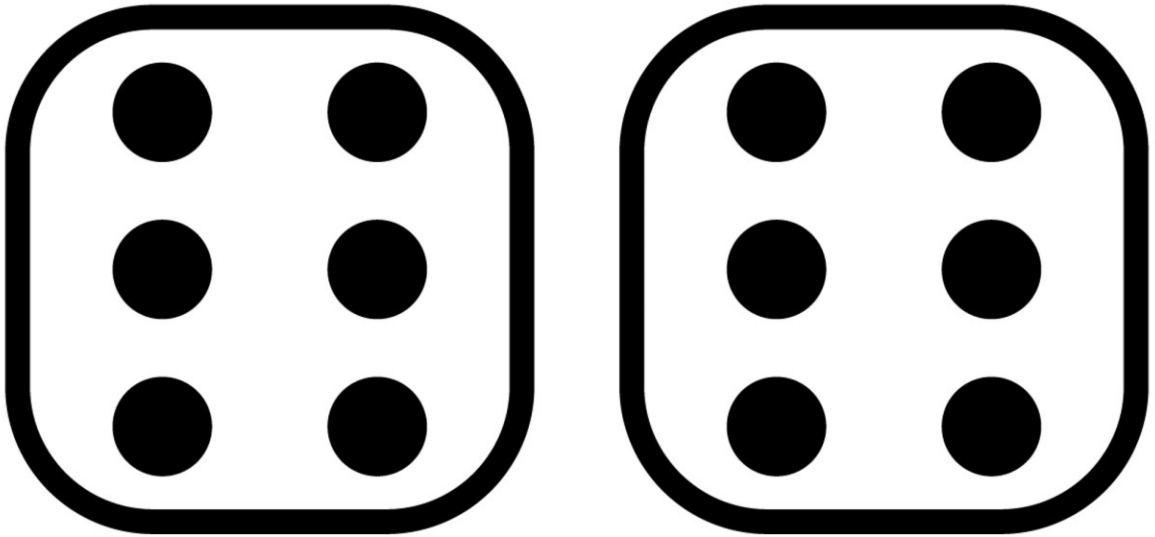

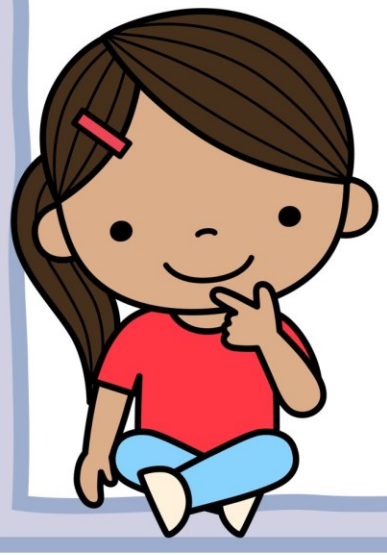

Hoeveel stippen tel je?

© JufJanina

10.

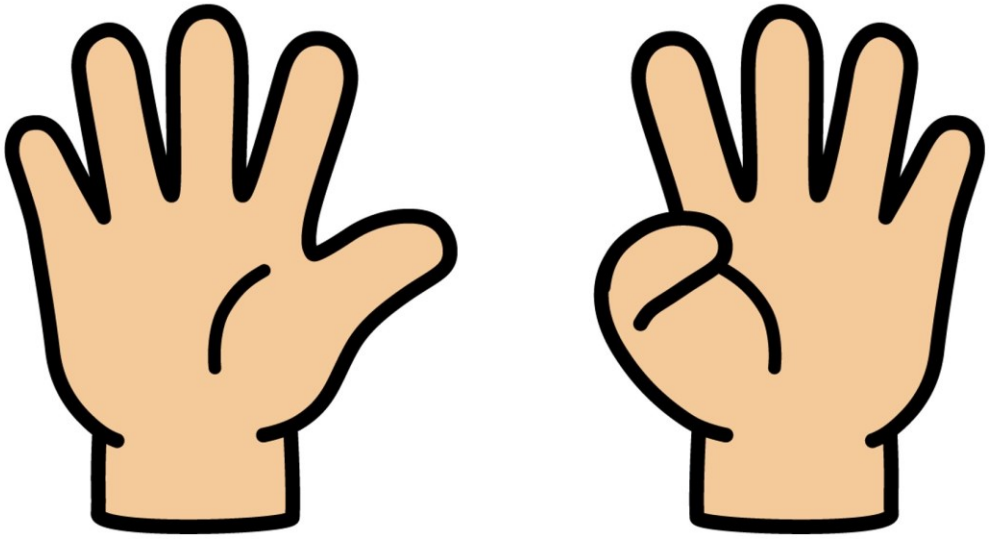

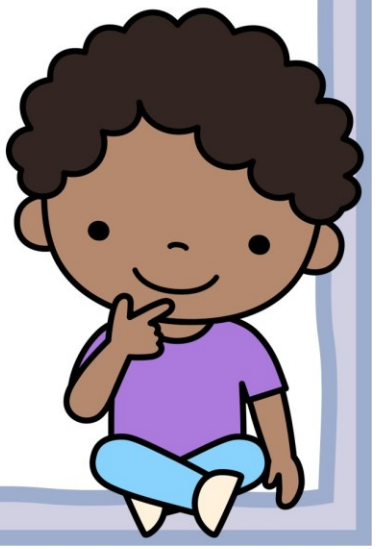

Welk getal is dit?

Naam:_____

Hoeveel?

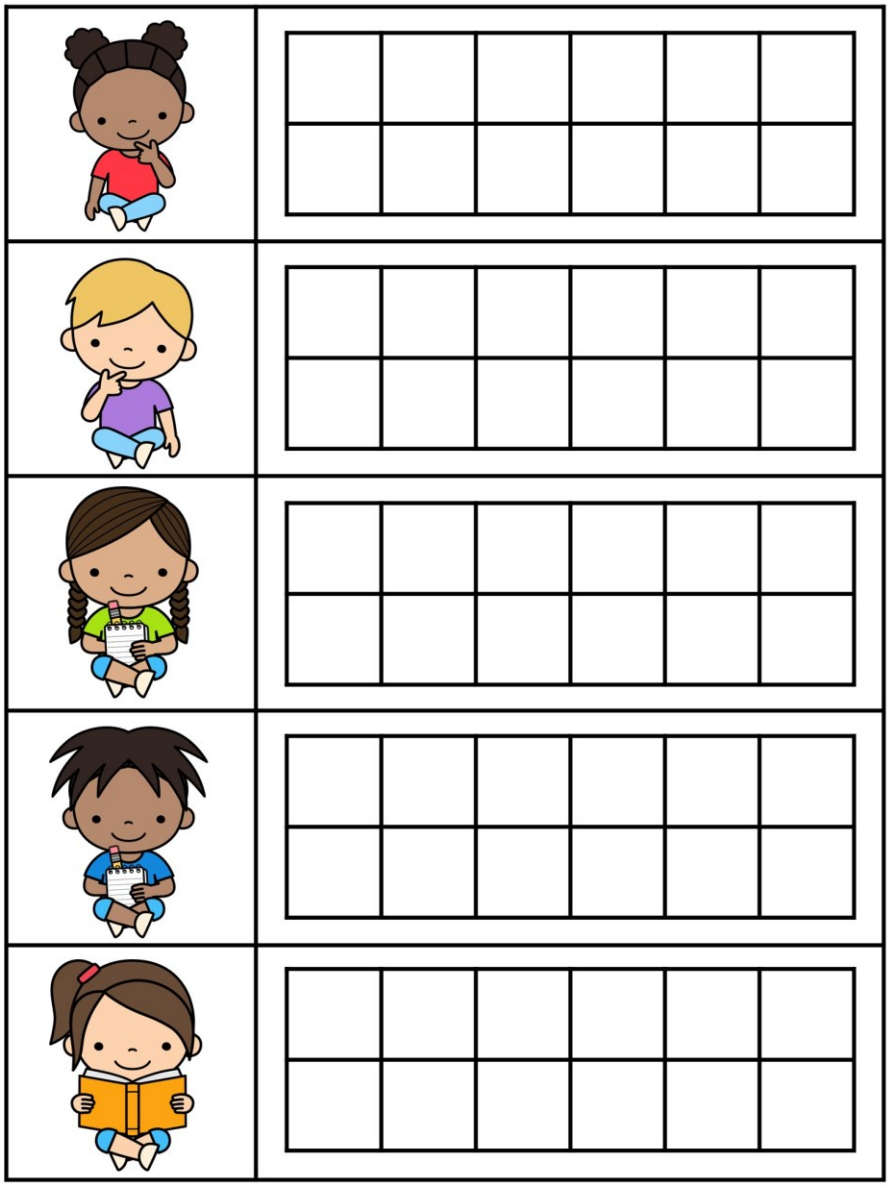

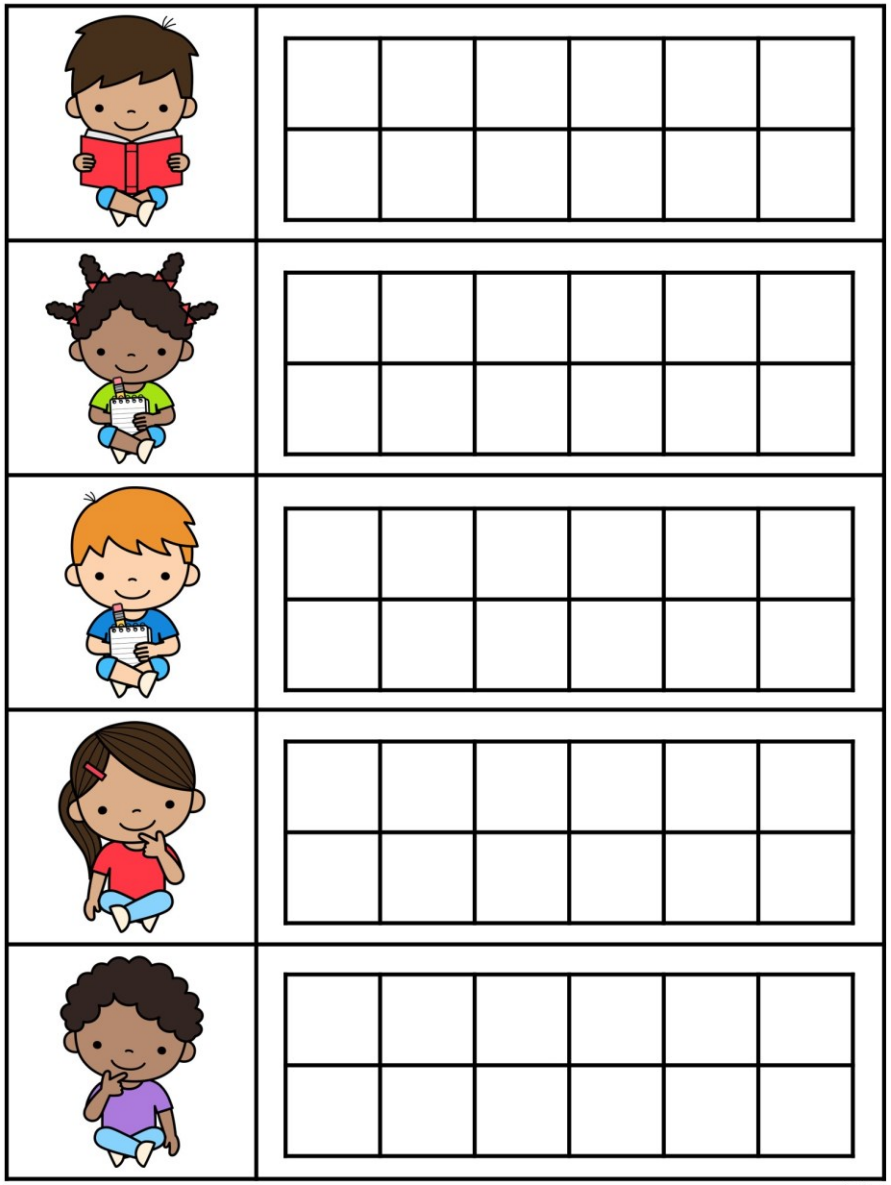

© JufJanina

antwoordenblad

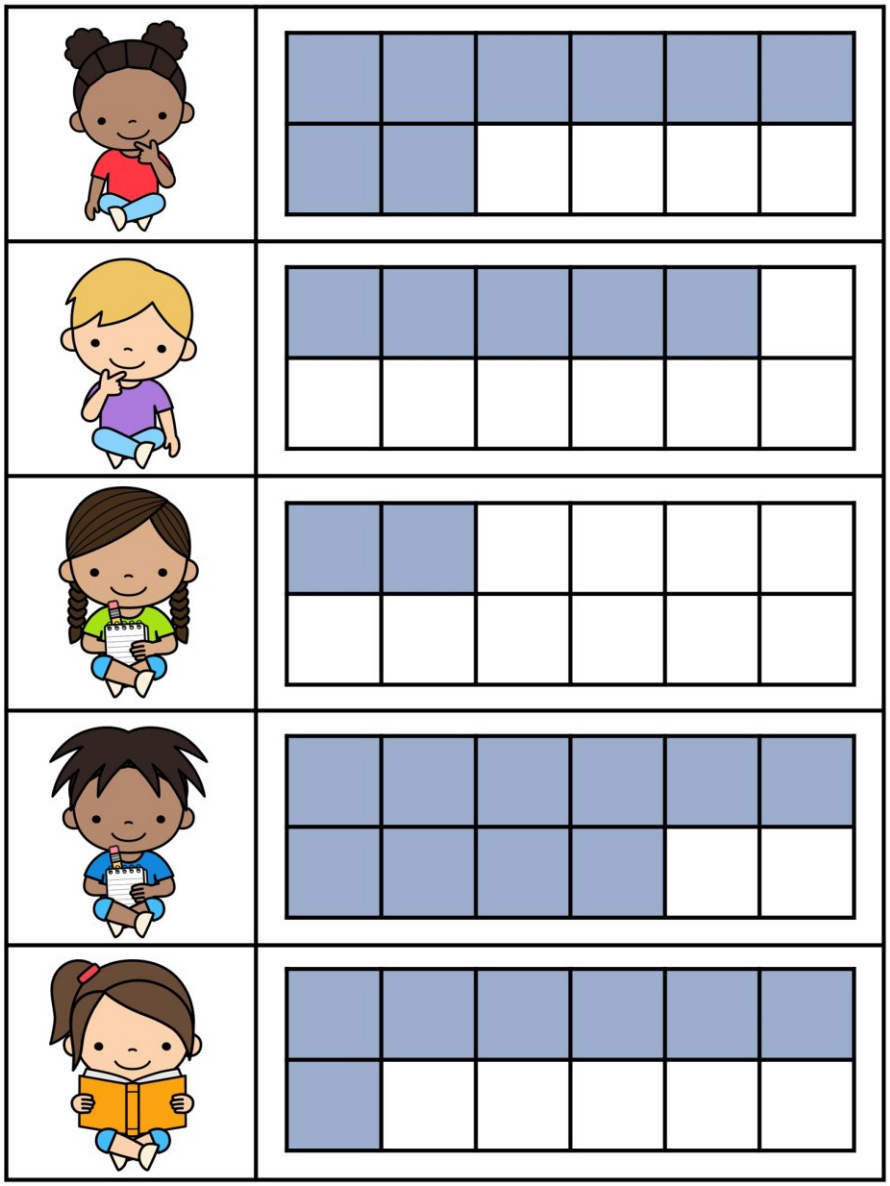

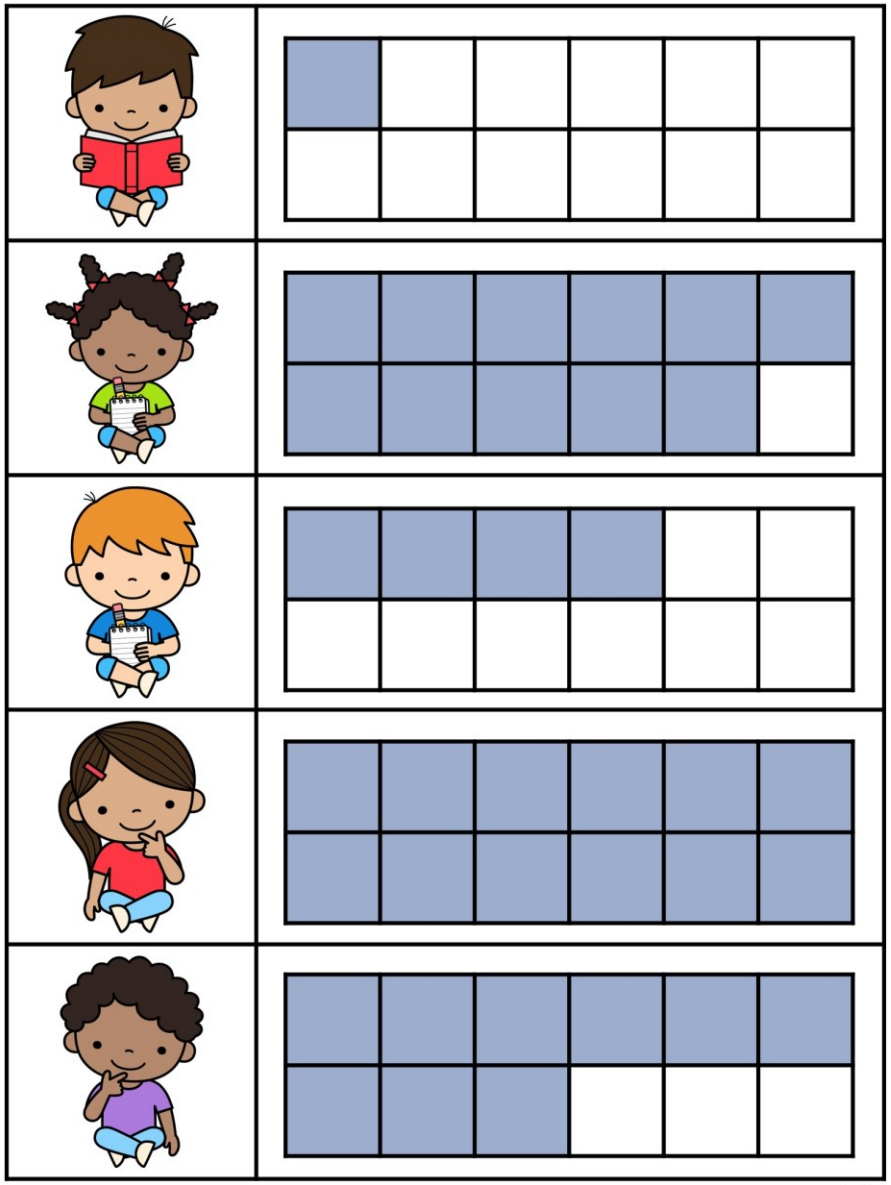

© JufJanina

Naam:_____

hoeveel?

schrijf het getal op

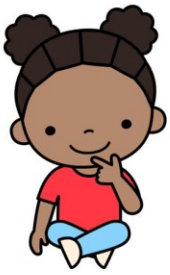		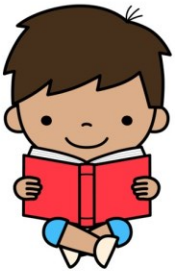	
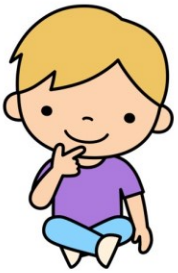		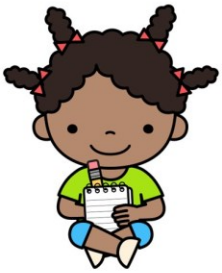	
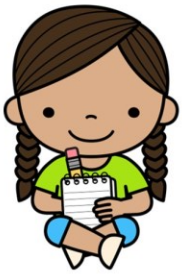		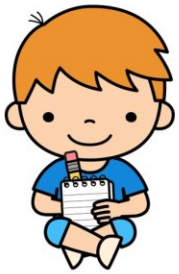	
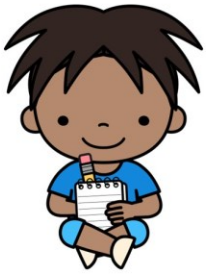		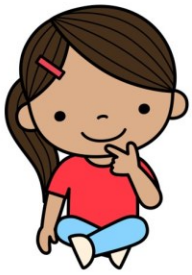	
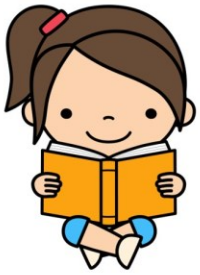		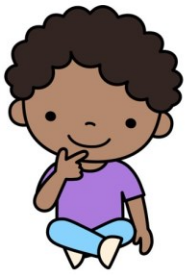	

© Jufdanina

antwoordenblad

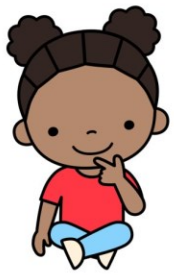	8	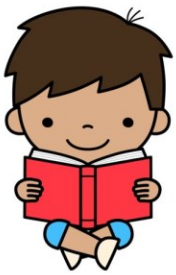	1
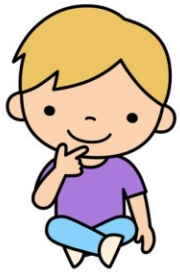	5	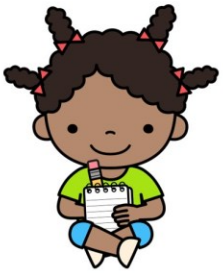	11
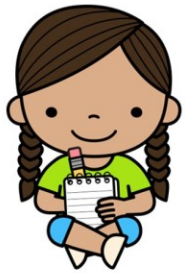	2	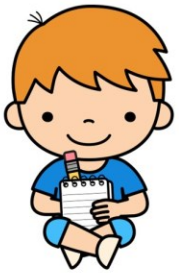	4
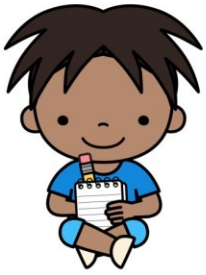	10	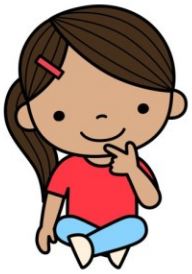	12
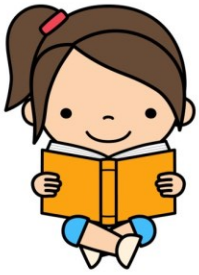	7	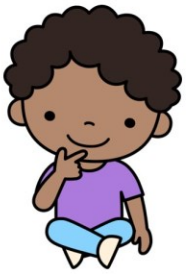	9

© JufJanina

Rekenspeurtocht tot 20

3.

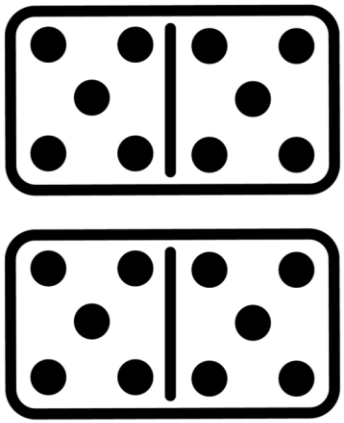

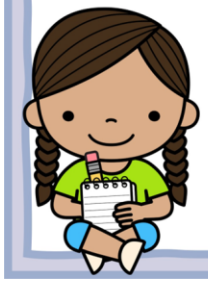

Hoeveel stippen tel je?

© Jufjanina

1.

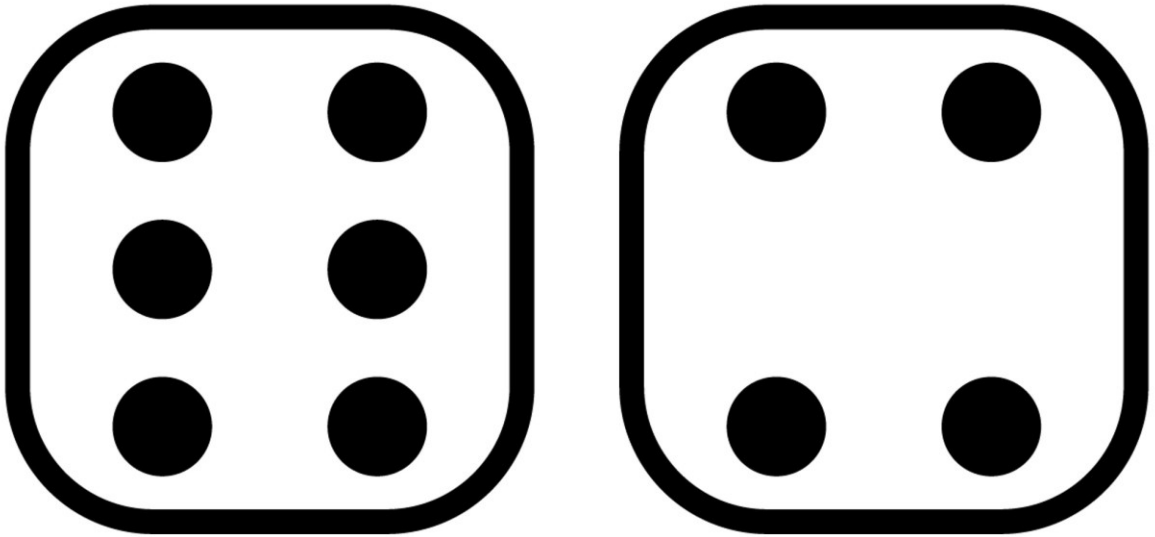

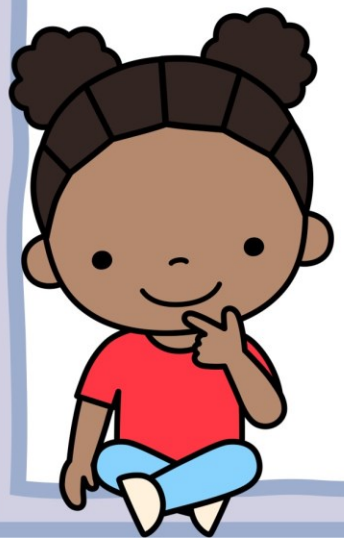

Hoeveel stippen tel je?

© JufJanina

2.

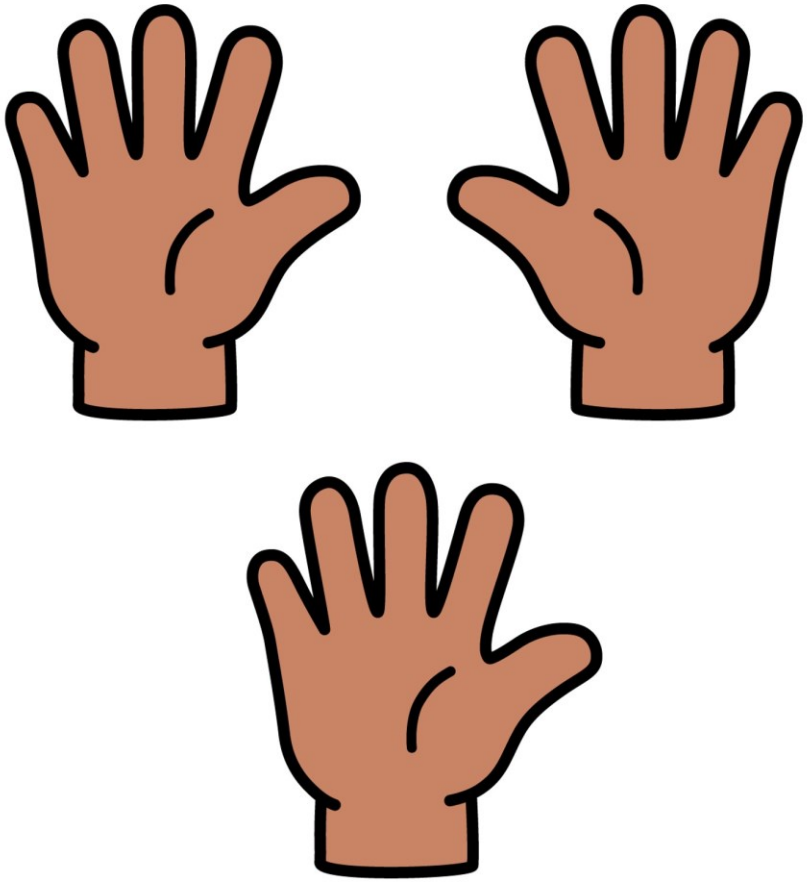

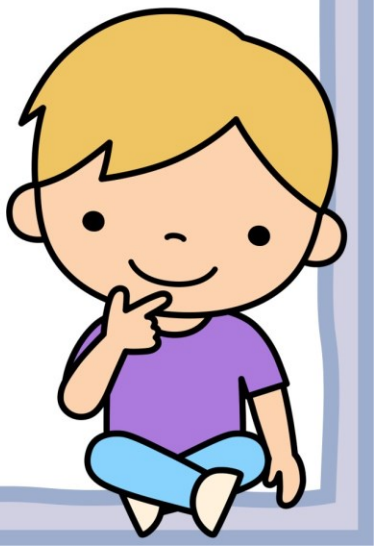

Welk getal is dit?

3.

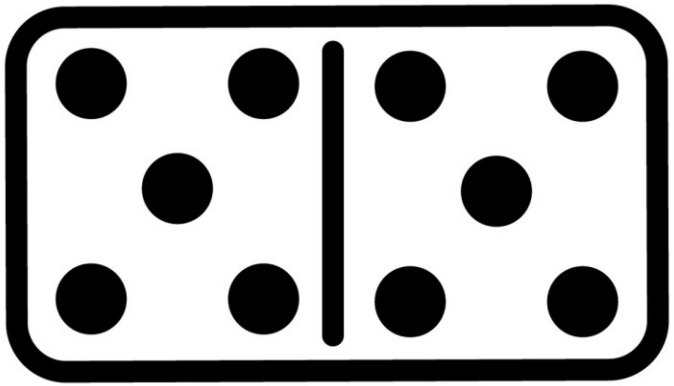

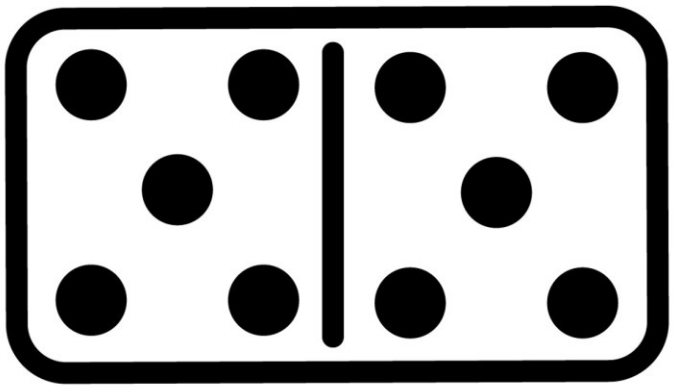

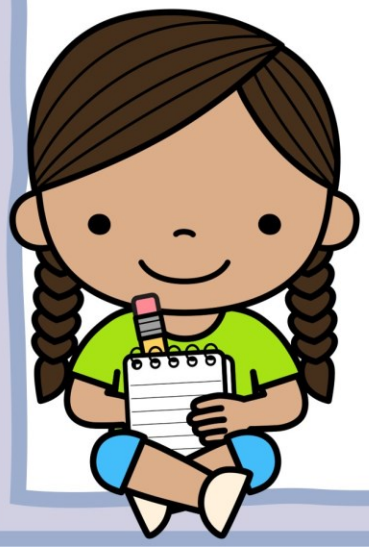

Hoeveel stippen tel je?

© JufJanina

4.

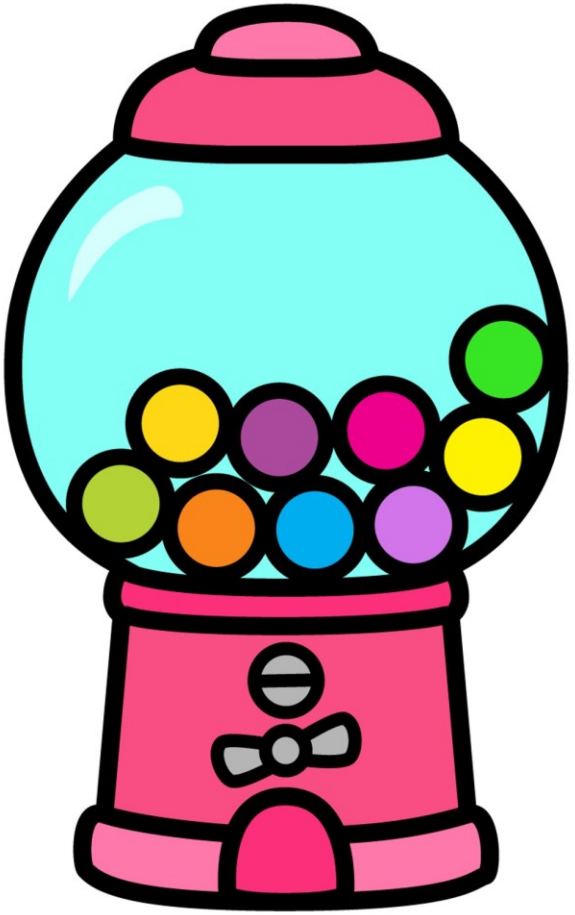

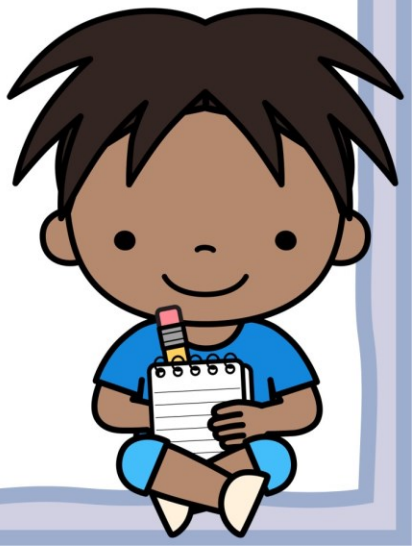

Hoeveel kauwgomballen tel je?

5.

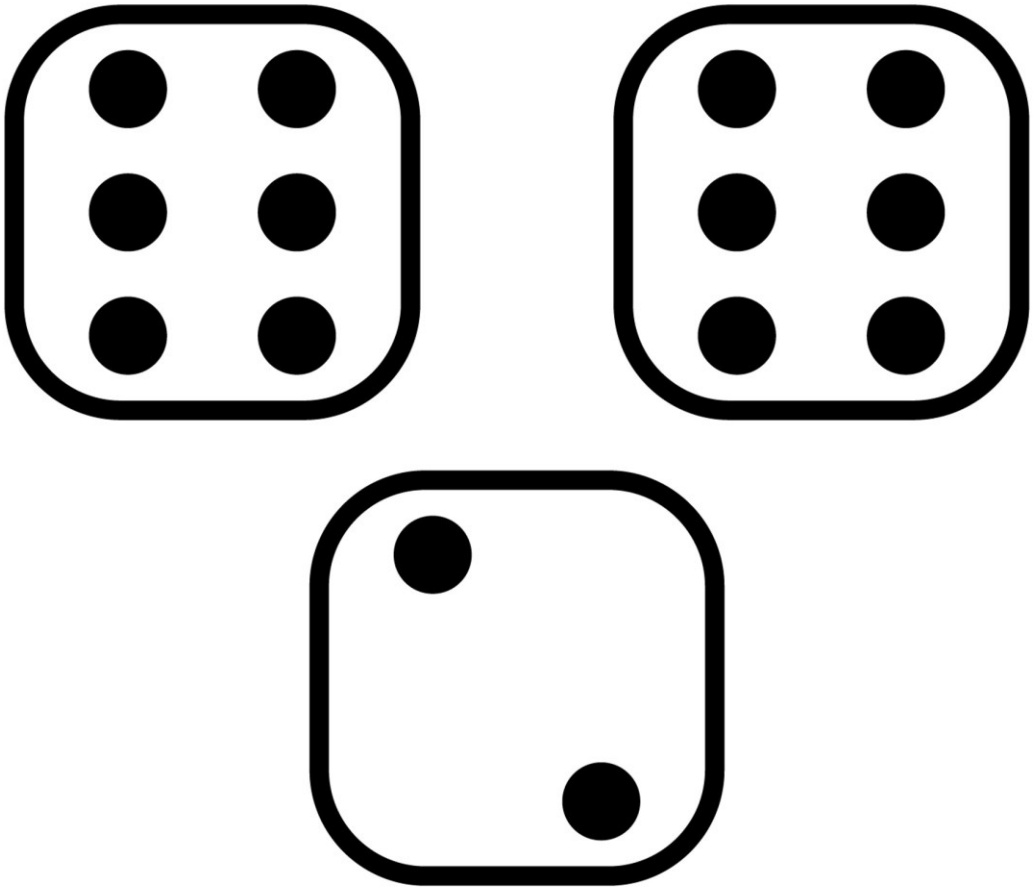

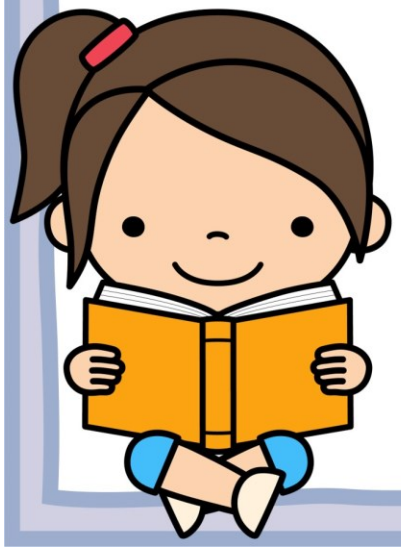

Hoeveel stippen tel je?

© JufJanina

6.

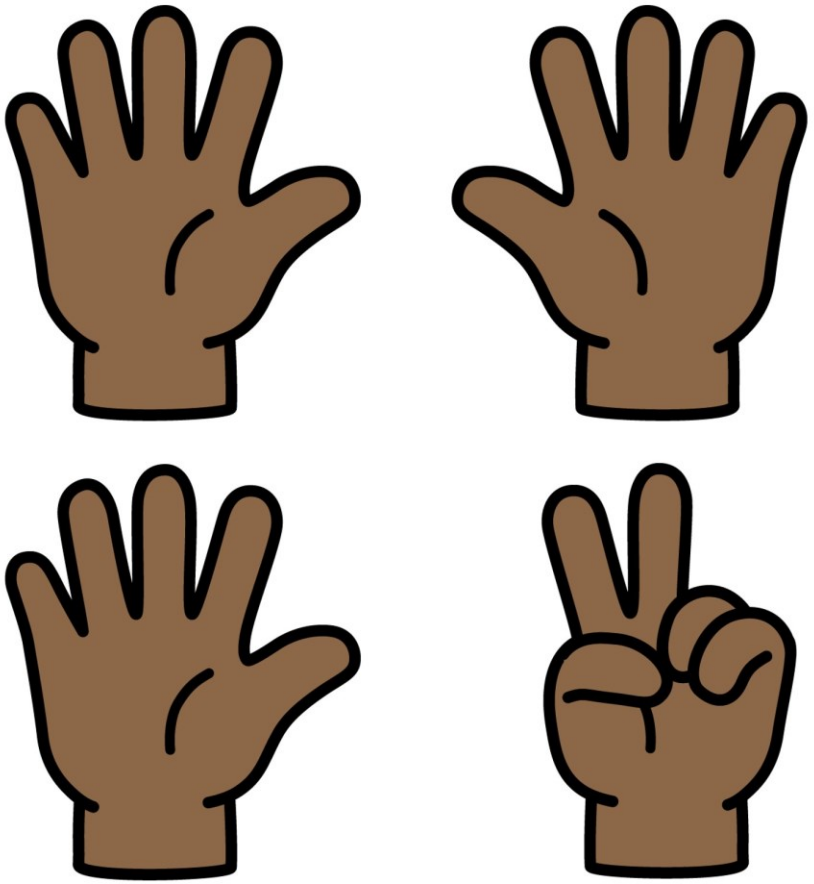

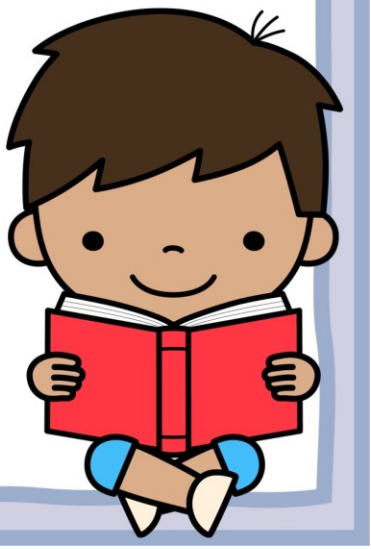

Welk getal is dit?

7.

Hoeveel stippen tel je?

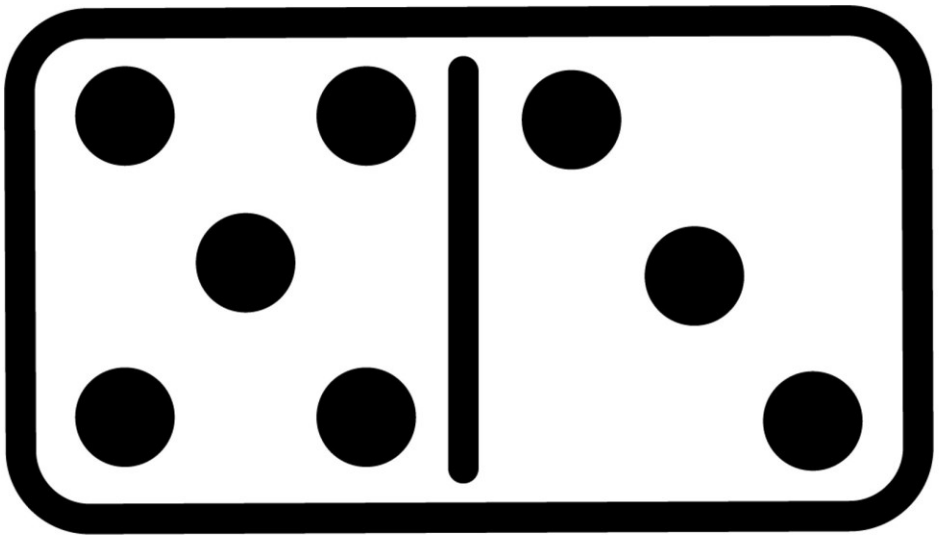

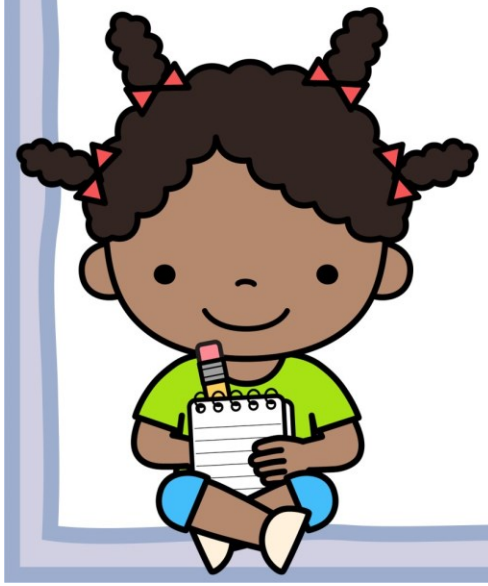

© JufJanina

8.

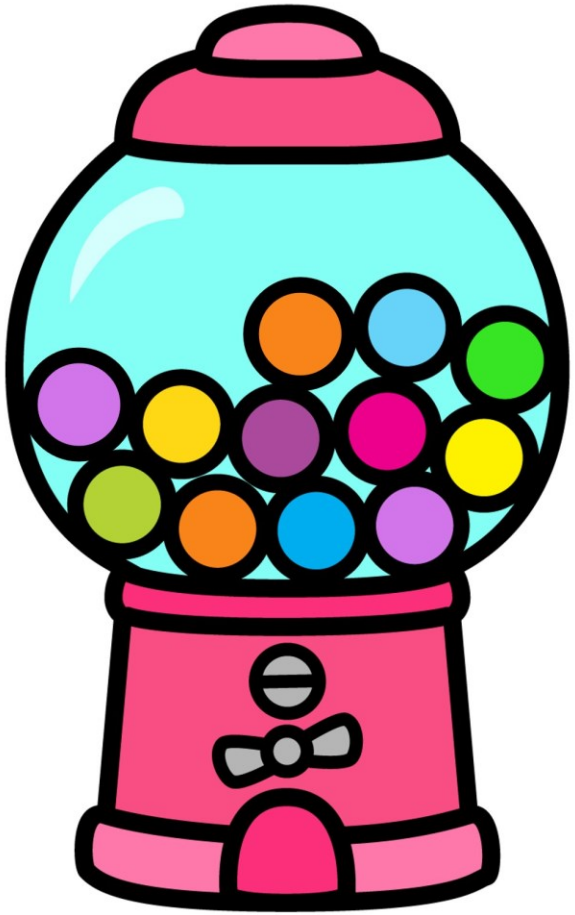

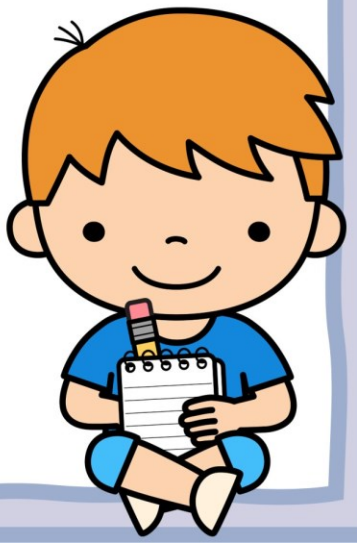

Hoeveel kauwgomballen tel je?

9.

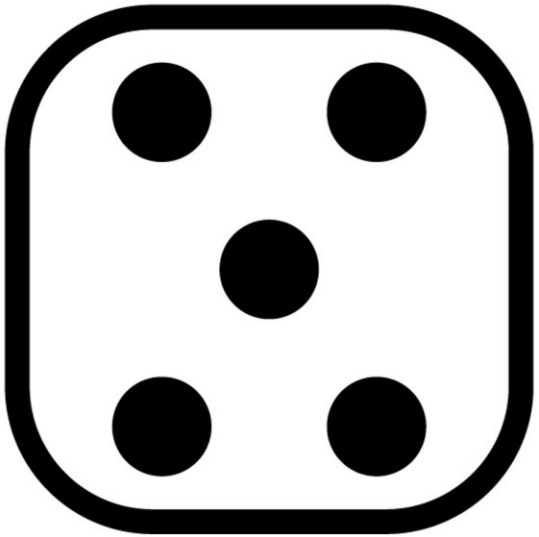

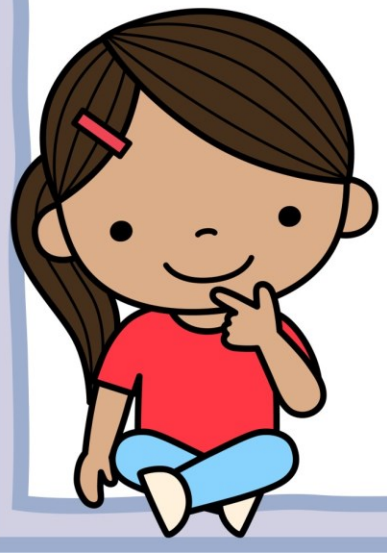

Hoeveel stippen tel je?

© JufJanina

10.

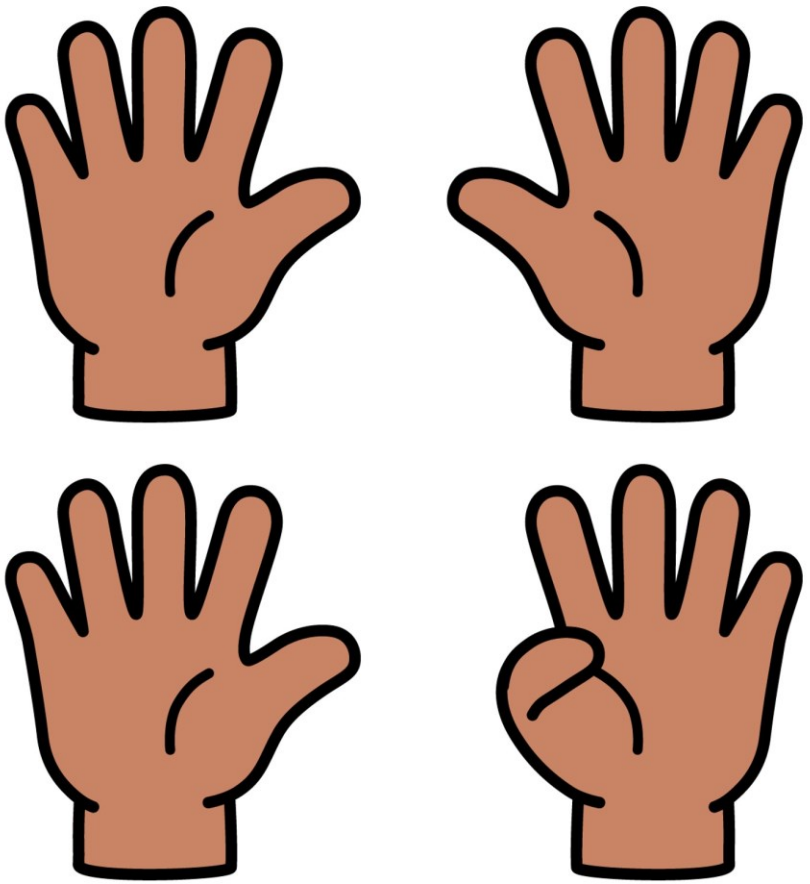

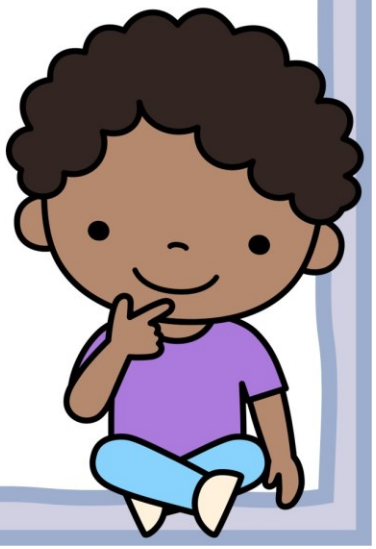

Welk getal is dit?

Naam:_____

Hoeveel?

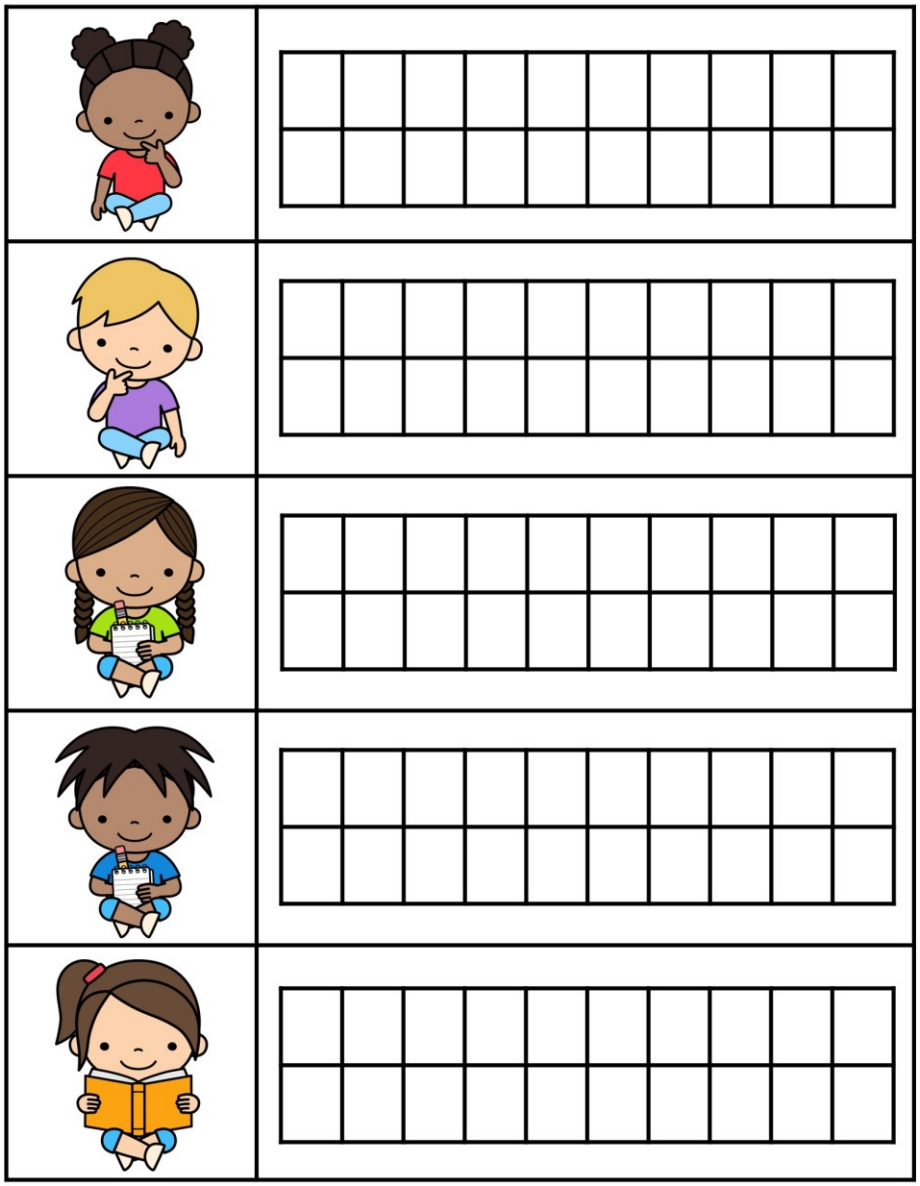

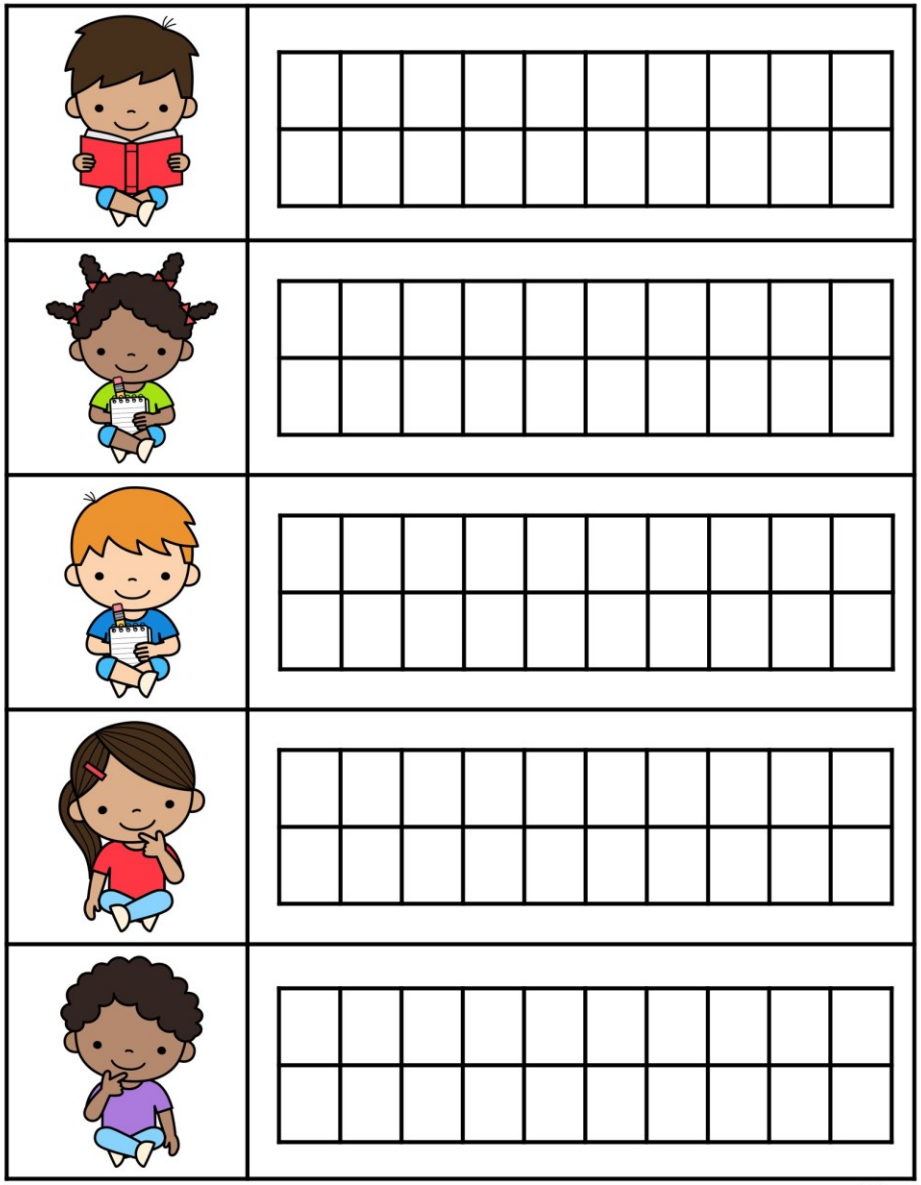

© JufJanina

Naam:_____

Hoeveel?

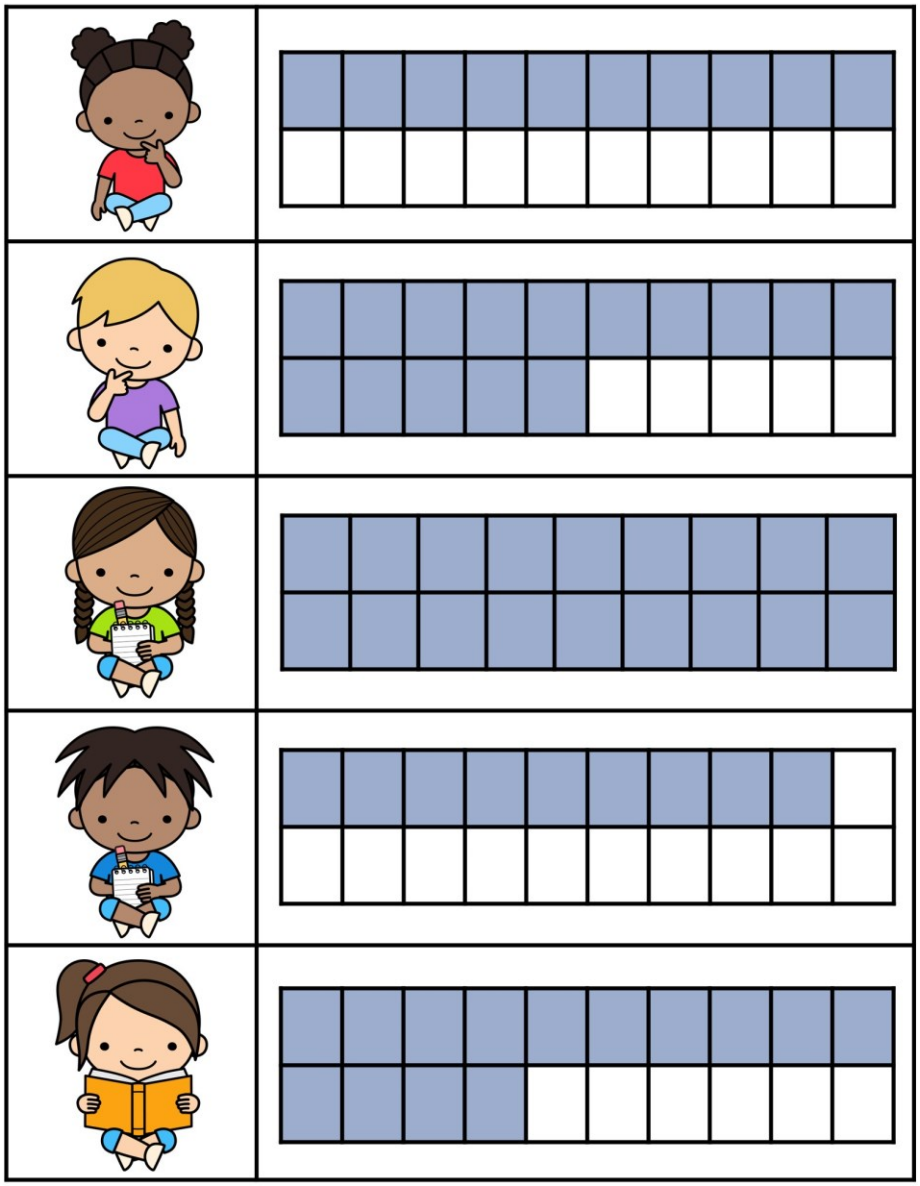

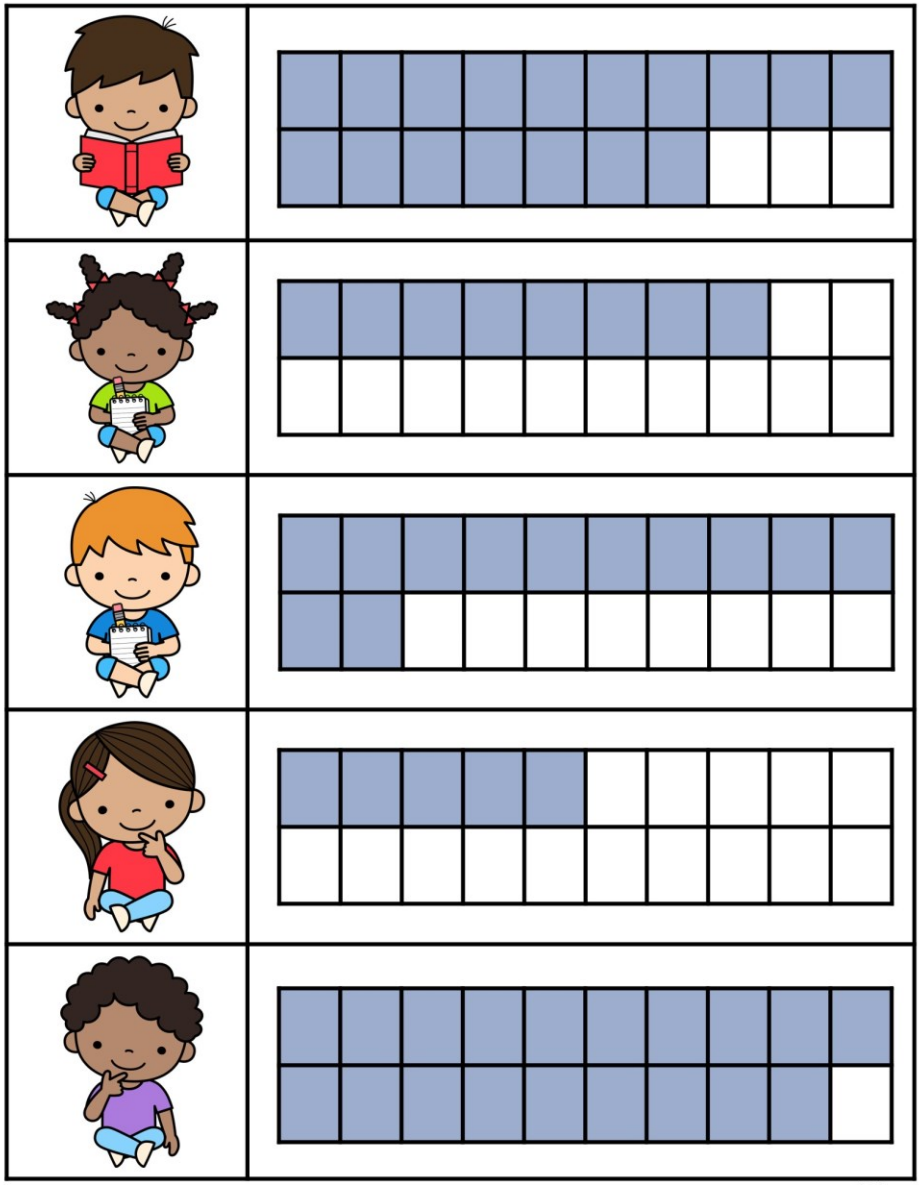

© JufJanina

Naam:_____

hoeveel?

schrijf het getal op

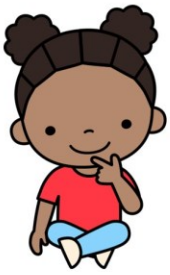		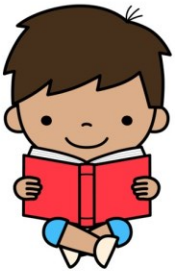	
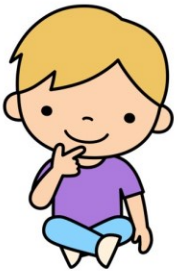		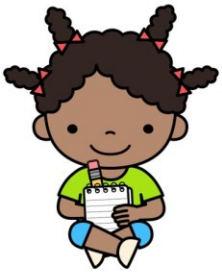	
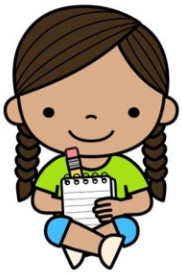		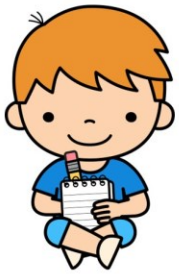	
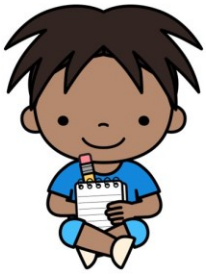		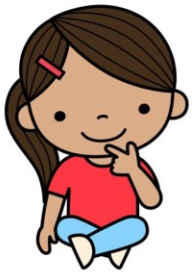	
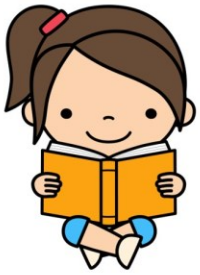		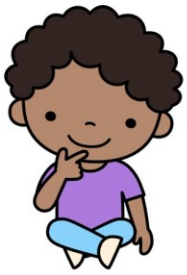	

© Jufdanina

antwoordenblad

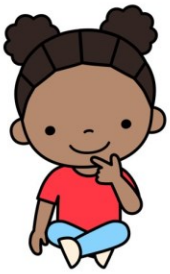	10	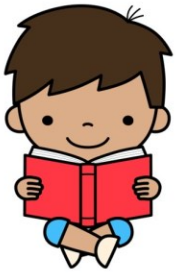	17
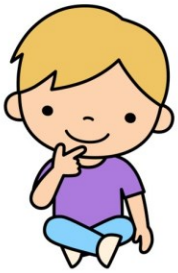	15	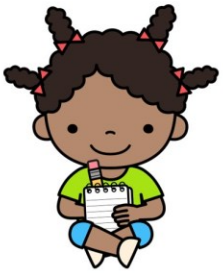	8
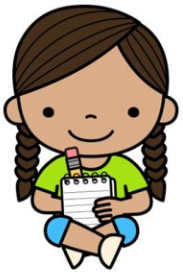	20	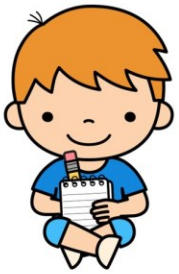	12
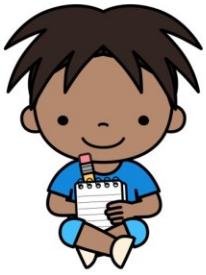	9	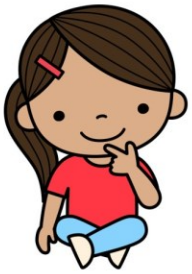	5
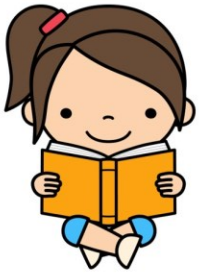	14	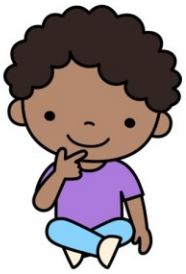	19

© JufJanina