# Reken in het rond
# Boeken tellen

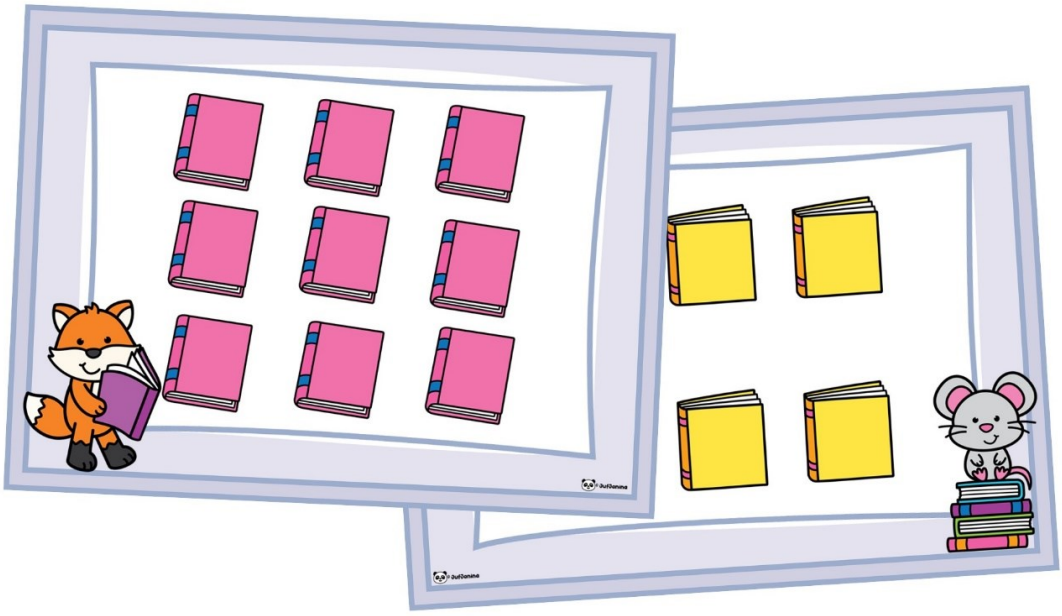

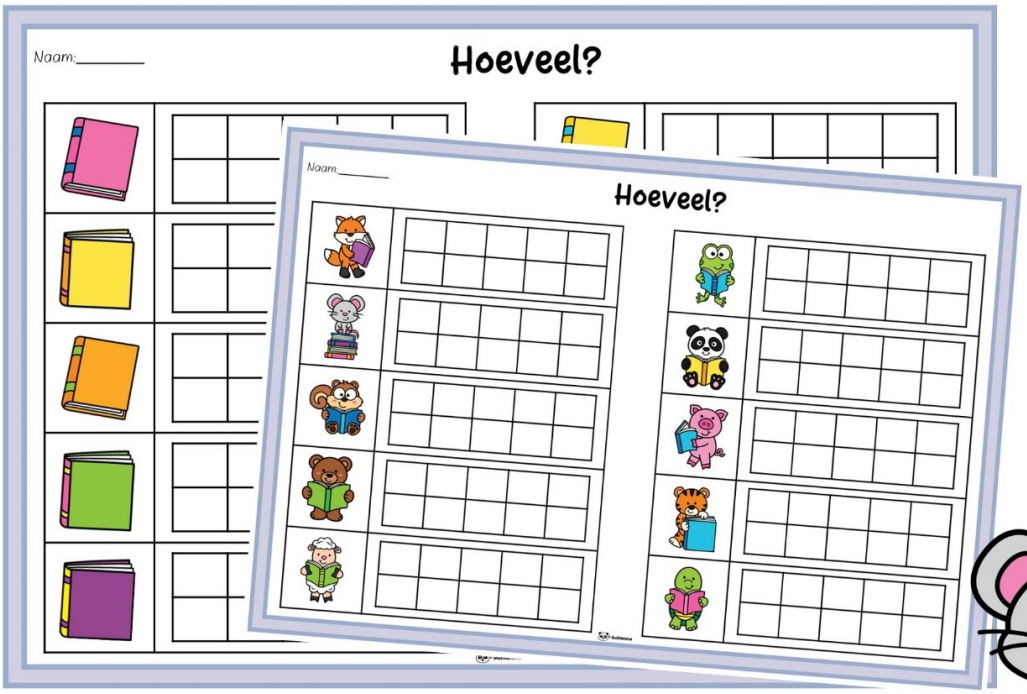


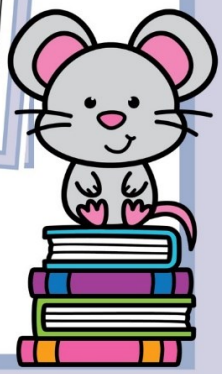

© JufJanina

# uitleg

Hang de kaartjes buiten op het schoolplein en laat de kinderen het juiste aantal vakjes inkleuren op het werkblad. Er is ook een werkblad waarbij de kinderen de getallen erbij kunnen schrijven.

De kinderen kunnen de antwoorden zelfstandig controleren door het antwoordenblad of je houdt deze als leerkracht bij je.

De kinderen moeten goed kijken welke boek ze aan het tellen zijn of je kunt ervoor kiezen dat ze naar het dier moeten zoeken en daarbij de boeken moeten tellen.

**Tekst & vormgeving: Janina Folkersma**
**© 2024**
Alle rechten voorbehouden. Niets uit deze uitgave mag worden vermenigvuldigd en/of openbaar gemaakt worden door middel van druk, fotokopie, microfilm, publicatie op internet, of op welke wijze dan ook zonder voorafgaande toestemming van de auteur/uitgever. Dit zijn aangekochte afbeeldingen van bovenstaande illustrators.

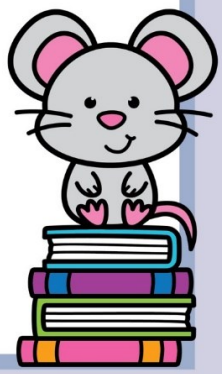

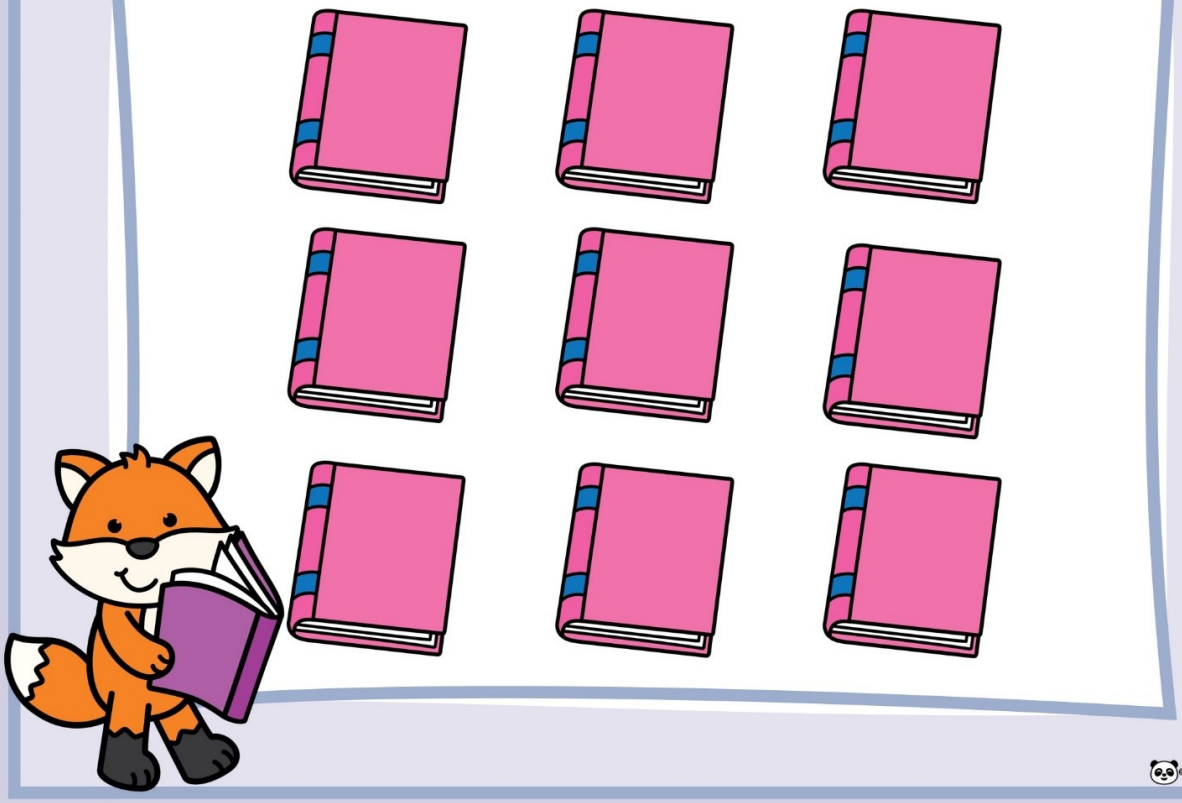

© DufDanina

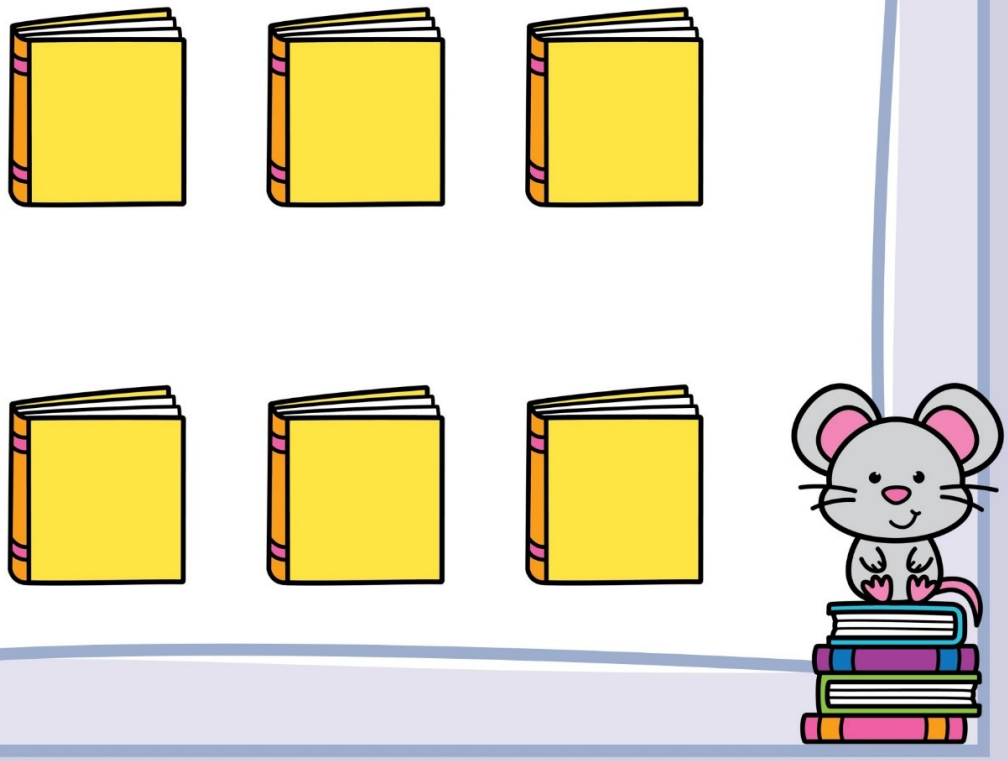

© DufDanina

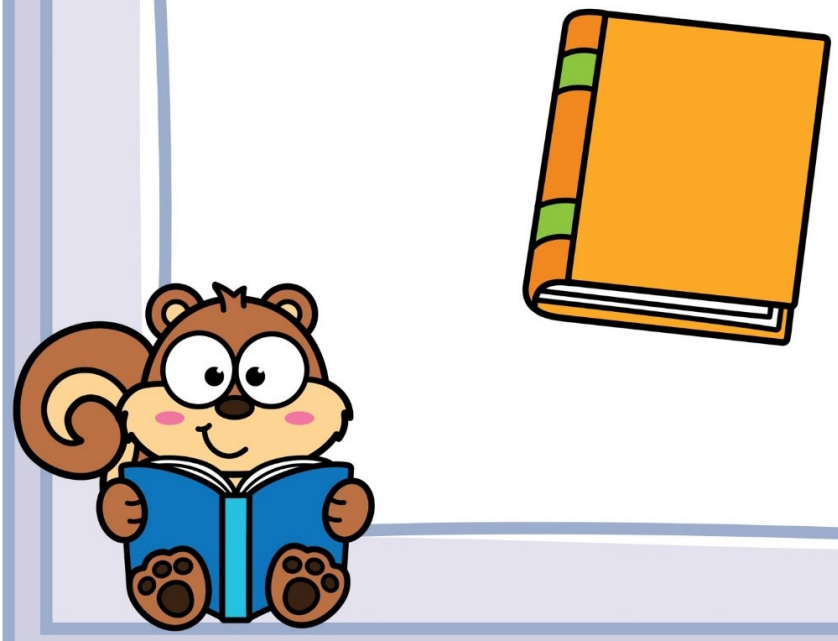

© Jufianina

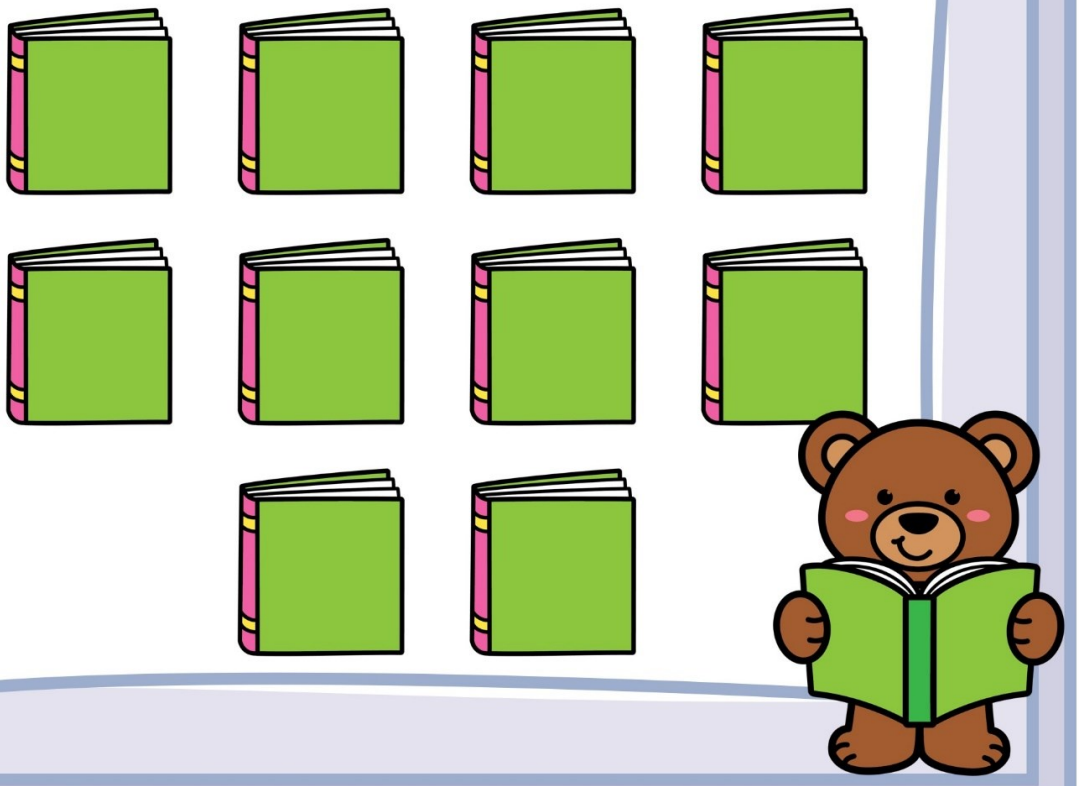

© Jufianina

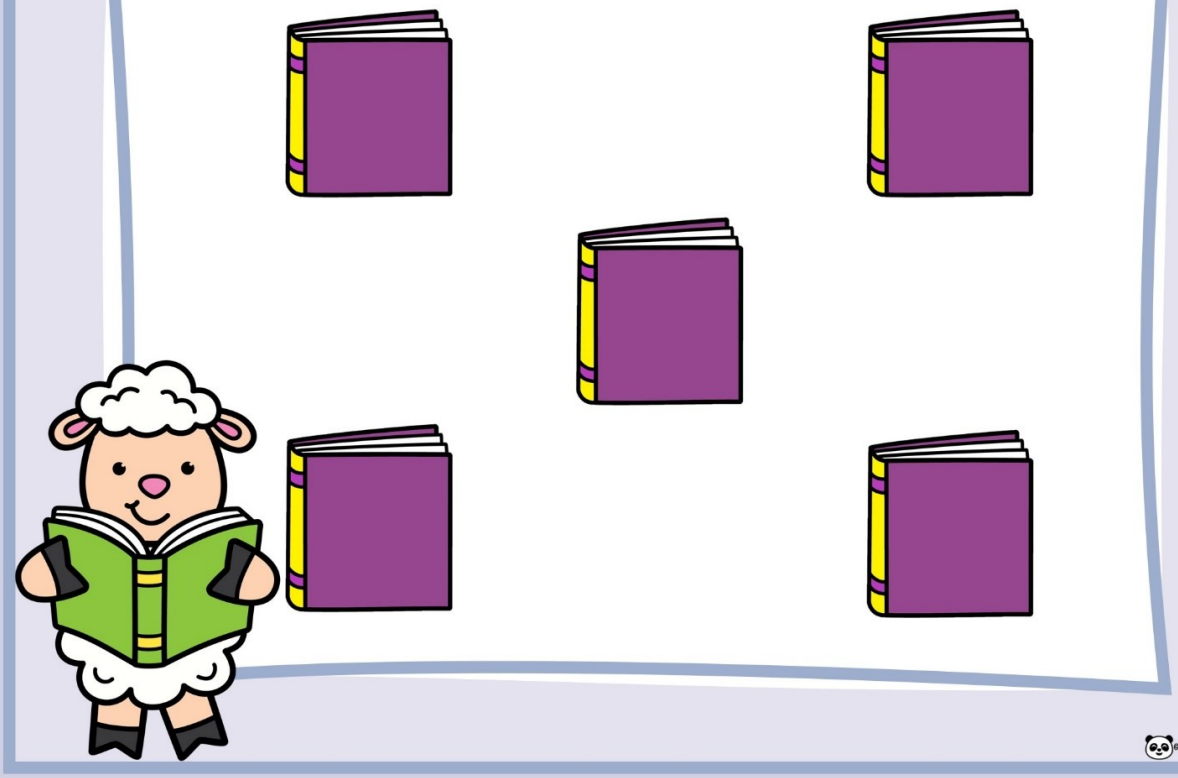

© DufDanina

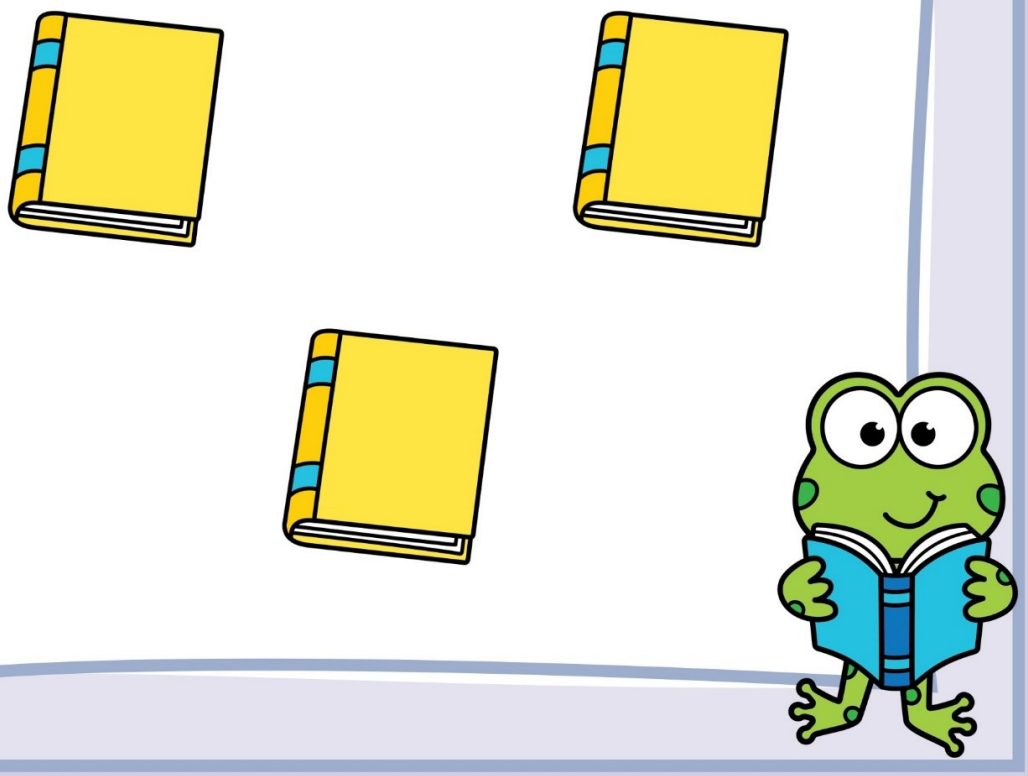

© DufDanina

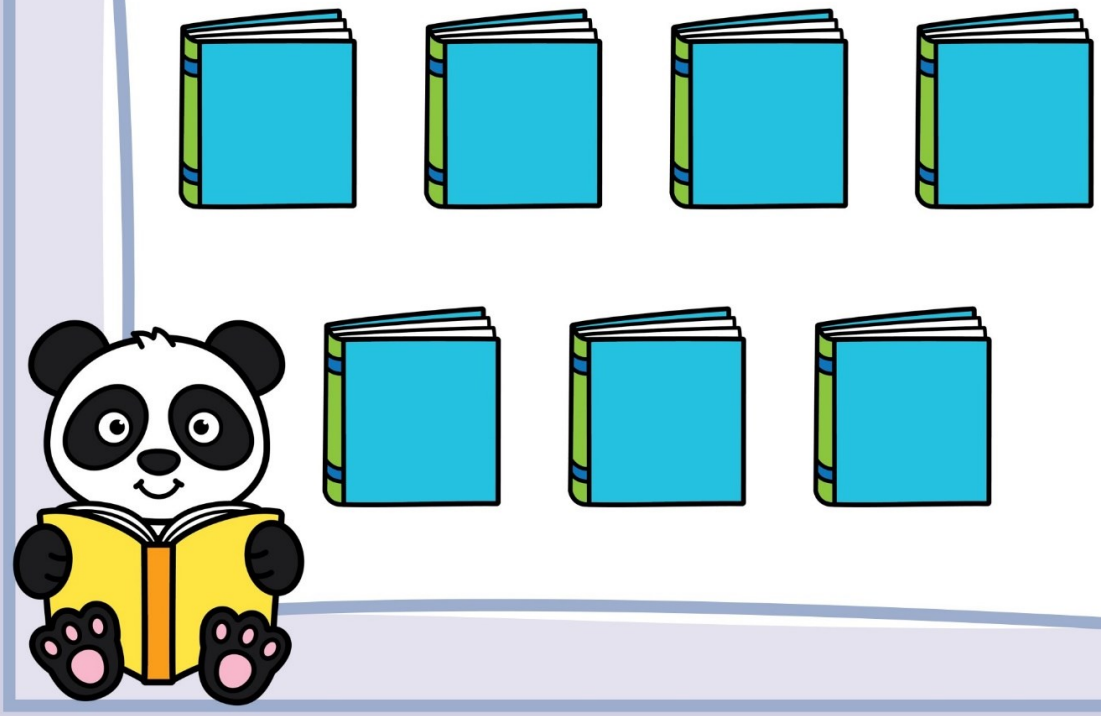

© Jufianina

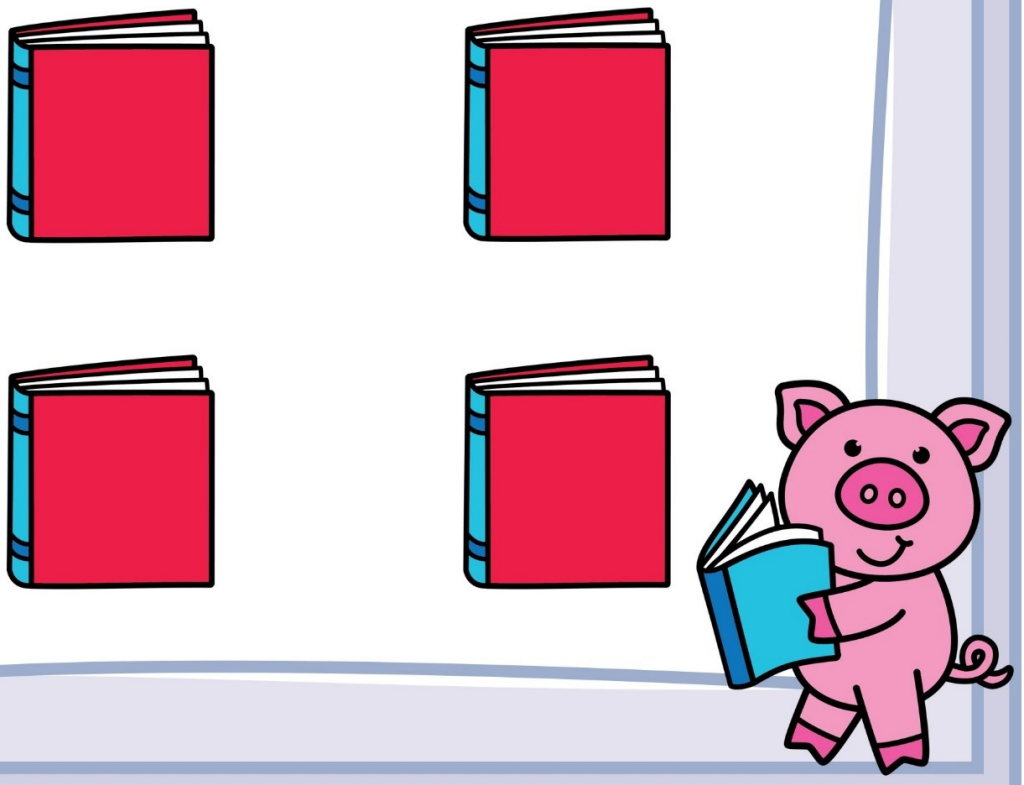

© Jufianina

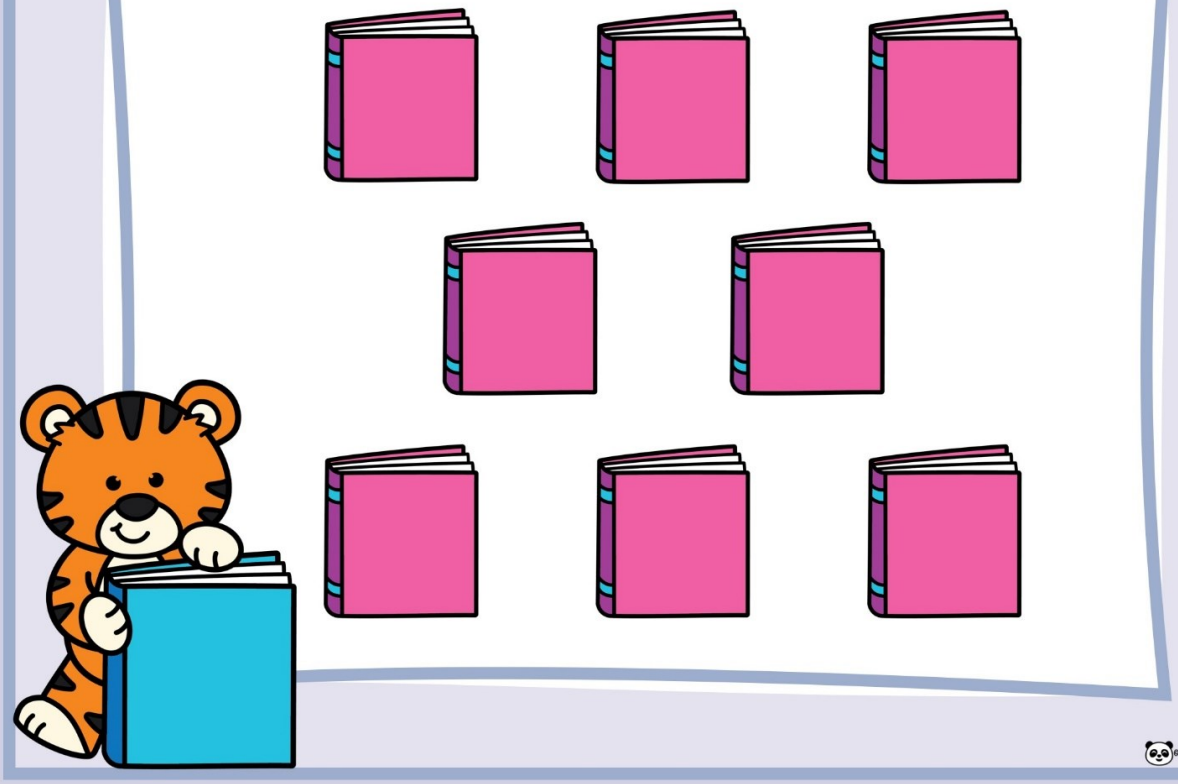

© Jufianina

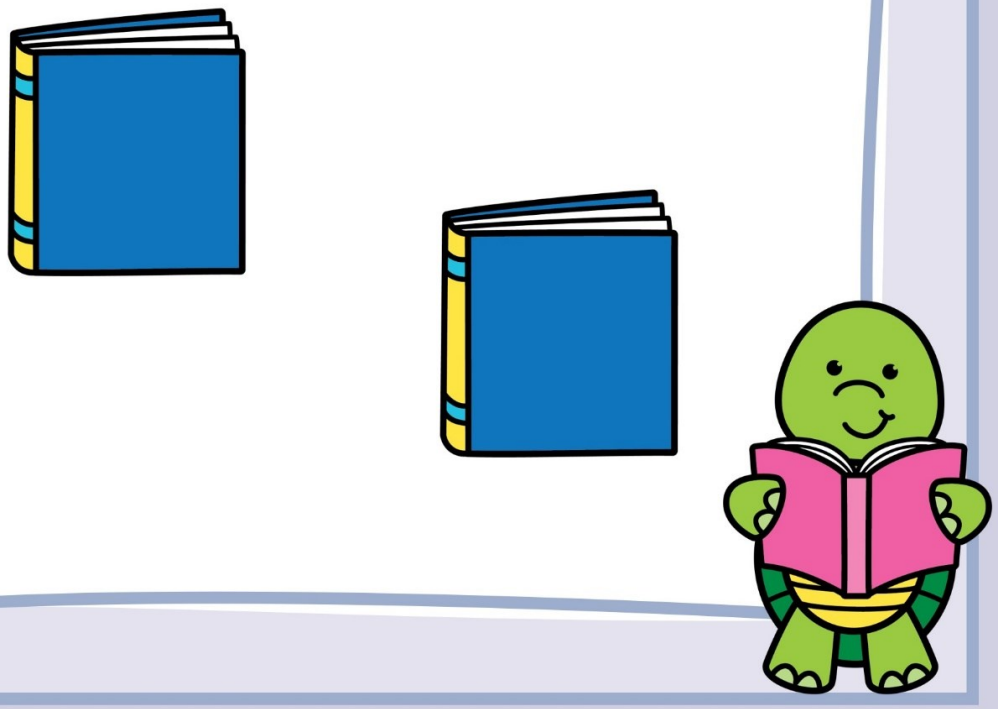

© Jufianina

Naam:_____

# Hoeveel?

| | |
|---|---|
| 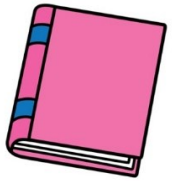 | |
| 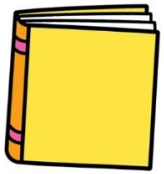 | |
| 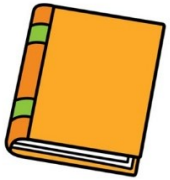 | |
| 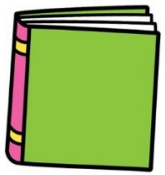 | |
| 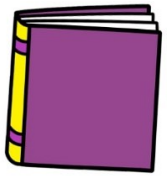 | |

| | |
|---|---|
| 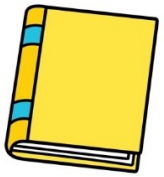 | |
| 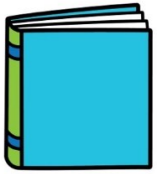 | |
| 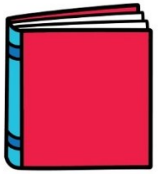 | |
| 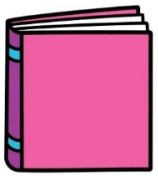 | |
| 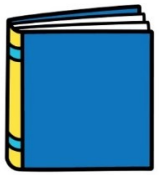 | |

© JufJanina

# antwoorden

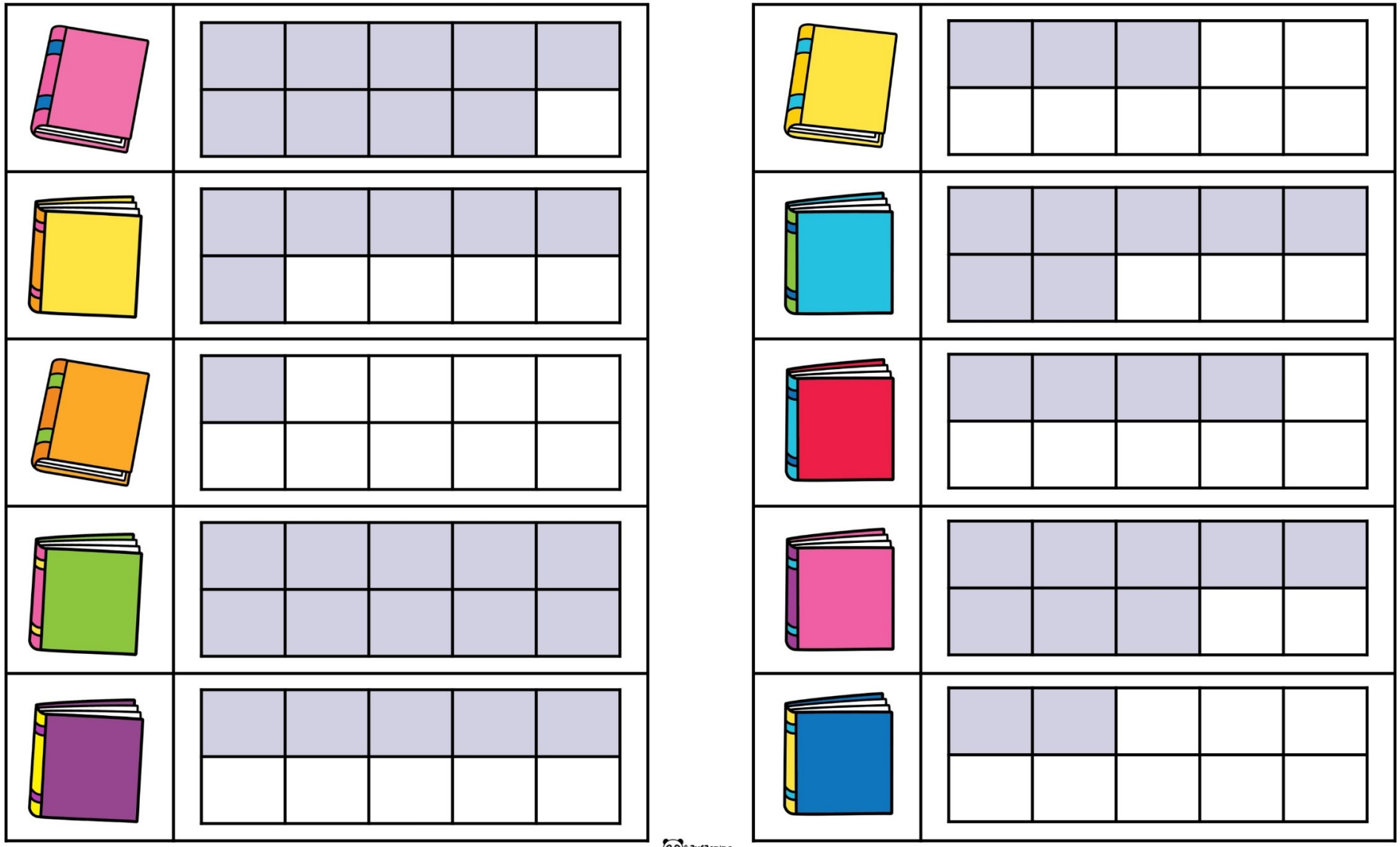

© JufJanina

Naam:_____

# Hoeveel?

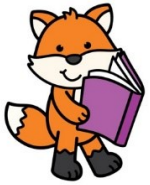

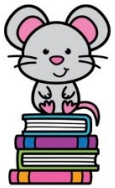

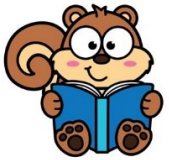

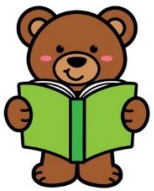

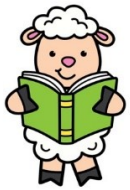

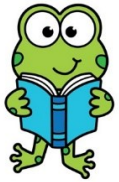

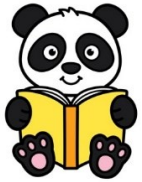

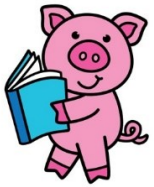

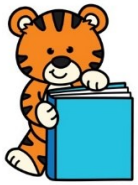

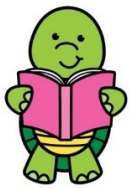

© JufJanina

# antwoorden

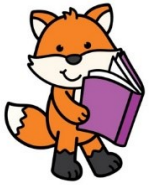

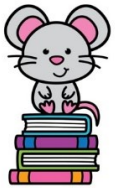

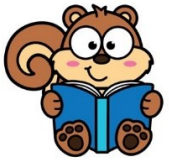

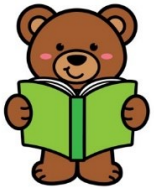

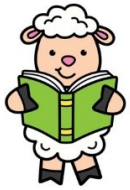

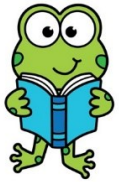

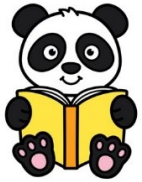

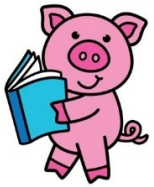

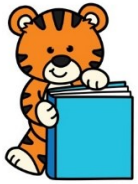

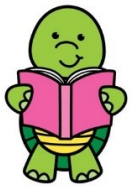

© Jufvanina

Naam:_____

# hoeveel?

schrijf het getal op

| | |
|---|---|
| 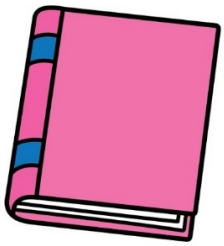 | |
| 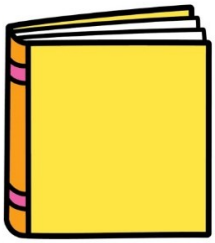 | |
| 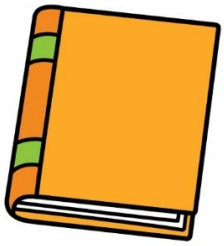 | |
| 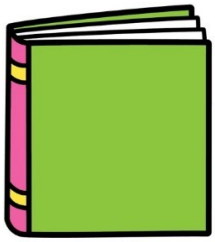 | |
| 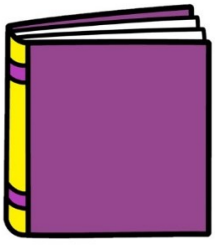 | |

| | |
|---|---|
| 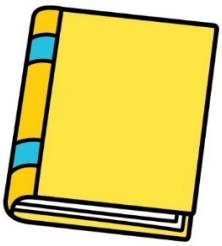 | |
| 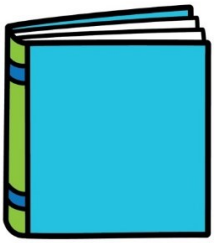 | |
| 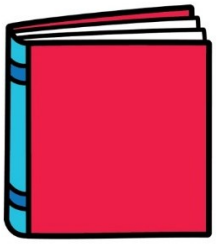 | |
| 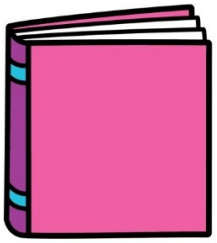 | |
| 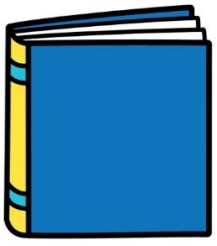 | |

© Jufdanina

Naam:_____

# hoeveel?

schrijf het getal op

| | |
|---|---|
| 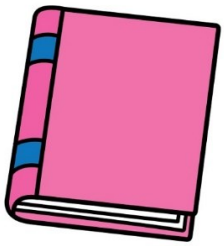 | 9 |
| 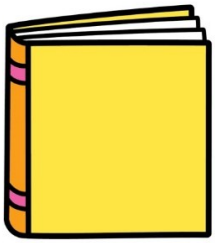 | 6 |
| 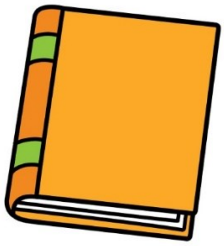 | 1 |
| 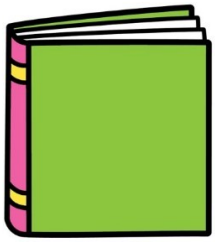 | 10 |
| 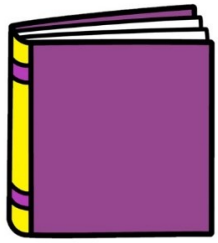 | 5 |

| | |
|---|---|
| 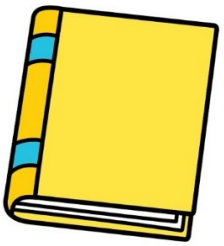 | 3 |
| 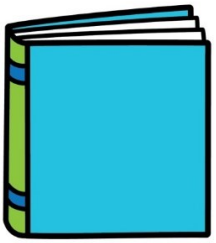 | 7 |
| 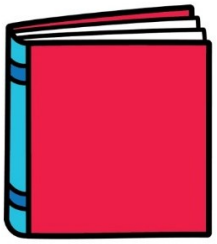 | 4 |
| 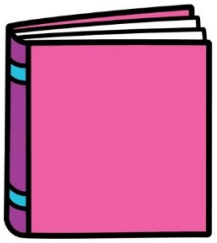 | 8 |
| 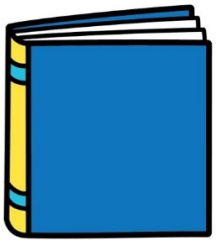 | 2 |

© Jufdanina

Naam:_____

# hoeveel?

schrijf het getal op

| | |
|---|---|
| 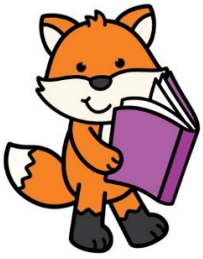 | |
| 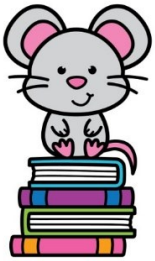 | |
| 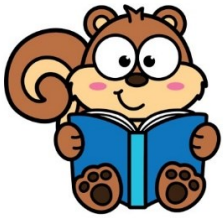 | |
| 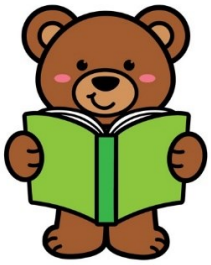 | |
| 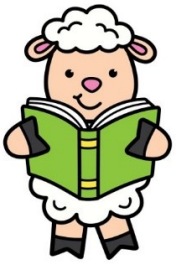 | |

| | |
|---|---|
| 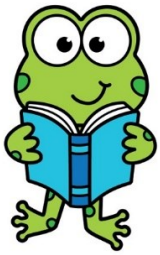 | |
| 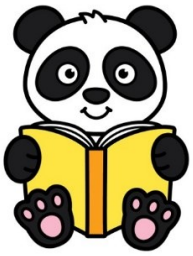 | |
| 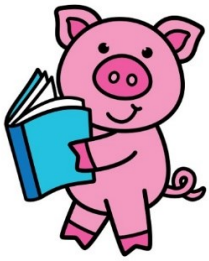 | |
| 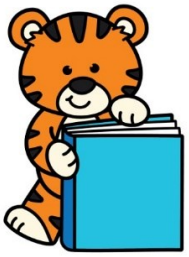 | |
| 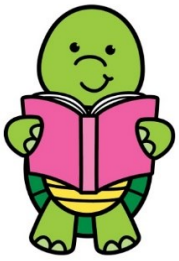 | |

Naam:_____

# hoeveel?

schrijf het getal op

| | | | |
|---|---|---|---|
| 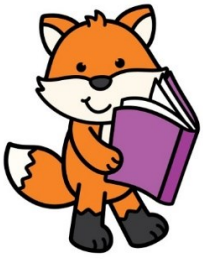 | 9 | 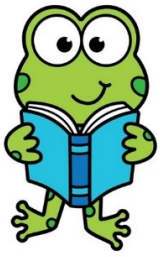 | 3 |
| 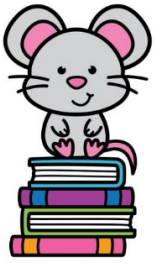 | 6 | 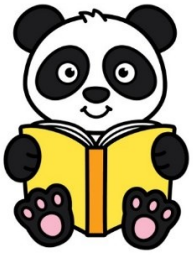 | 7 |
| 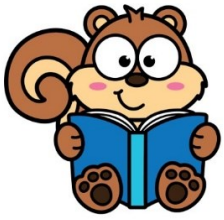 | 1 | 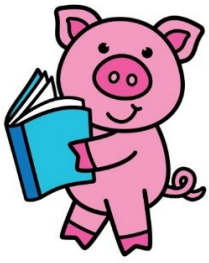 | 4 |
| 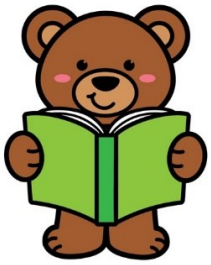 | 10 | 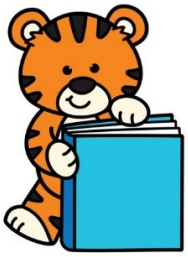 | 8 |
| 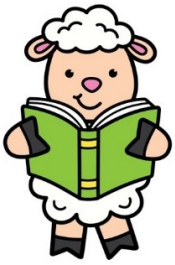 | 5 | 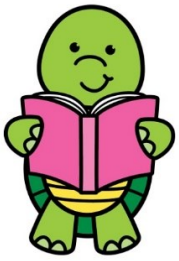 | 2 |

© Jufdanina